Eads, Eiffel and the Forth Bridge

The big 19th century
iron and steel bridges

1. How arches carry load: Eads Bridge
2. Two hinged arches: Garabit
3. Details of form in metal arches: Garabit and Mungstener
4. Influence of structural failure on subsequent design
5. Strength and safety in cantilever form: Forth Bridge

But first!

- An exercise to help with next week's homework and to help us identify the skills of your friends and neighbors in the class.
- Let's do a little statics exercise in the style of a *magazine quiz,* give yourself a point each time you know the answer to the questions that follow – we will sum points to find our statics gurus!

Q1

- In two dimensions what are the three equations of equilibrium?
  - (1)
  - (2)
  - (3)
- Give yourself a point if you know them.

Answer 1

- In two dimensions what are the three equations of equilibrium?
  - (1) $\Sigma F_x=0$
  - (2) $\Sigma F_y=0$
  - (3) $\Sigma M=0$
- Give yourself a point if you know them.

Q2

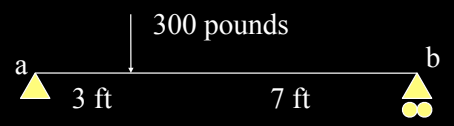

- Make a free body diagram of the following little bridge.

- Give yourself a point if you know how. ☺

Answer 2

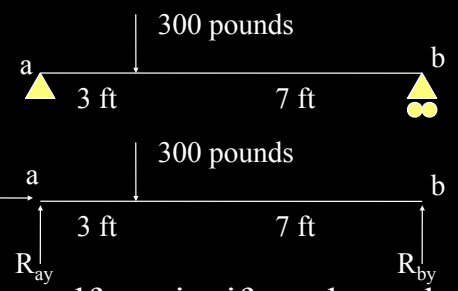

- Make a free body diagram of the following little bridge.

- Give yourself a point if you know how. ☺

Q3

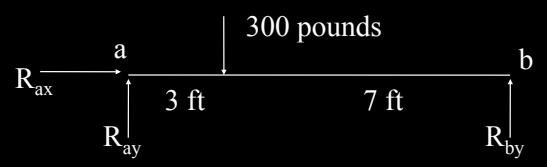

- Write the equation for sum of forces in the y

- Give yourself a point if you know how. ☺

Answer 3

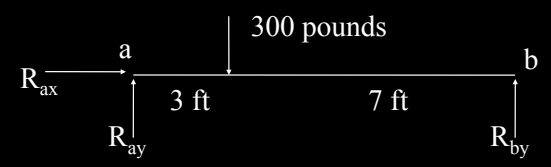

- Write the equation for sum of forces in the y

$\Sigma F_y=0 \quad R_{ay}-300+R_{by}=0 \quad R_{ay}+R_{by}=300$

- Give yourself a point if you know how. ☺

Q4

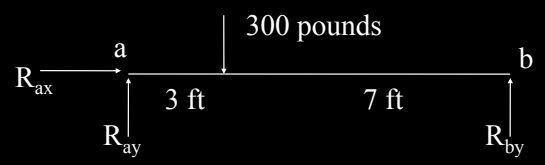

- Write the equation for sum of moments at a

- Give yourself a point if you know how. ☺

Answer 4

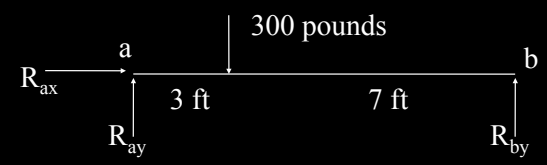

- Write the equation for sum of moments at a

$\Sigma M_a=0 \quad 10ft*R_{by}-3ft*300lbs=0$

$R_{by}=90lbs$

& $R_{ay}=300-90=210lbs$

- Give yourself a point if you know how. ☺

Q5

- I enjoy helping others because it helps me to understand concepts better too.
- Give yourself a point if you agree with the above statement.

Totals

- 1 – No worries, but expect to ask some questions of your new friends and neighbors (and just wait until I ask them to draw or write.. ☺)
- 2 – Hey this stuff is new to me! That's OK, lean on your friend and neighbors a bit
- 3 – Statics is neither your friend nor your enemy - help and be helped!
- 4 – Great, you know a lot and can help others, please do so!
- 5 – Statics Guru with a positive attitude. Your help is needed and expected!

Moving time (just for today)

- Establish the 3's, 4's and 5's..
- Find our way into groups of 2 or 3 – these are not permanent groups, don't fret!
- Introduce yourself

Moving time (just for today)

- Establish the 3's, 4's and 5's..
- Find our way into groups of 2 or 3 – these are not permanent groups, don't fret!
- Introduce yourself
- Please exchange contact information amongst your group (cell, email, whatever)
- Now we are ready!

Eads, Eiffel and the Forth Bridge

The big 19th century
iron and steel bridges

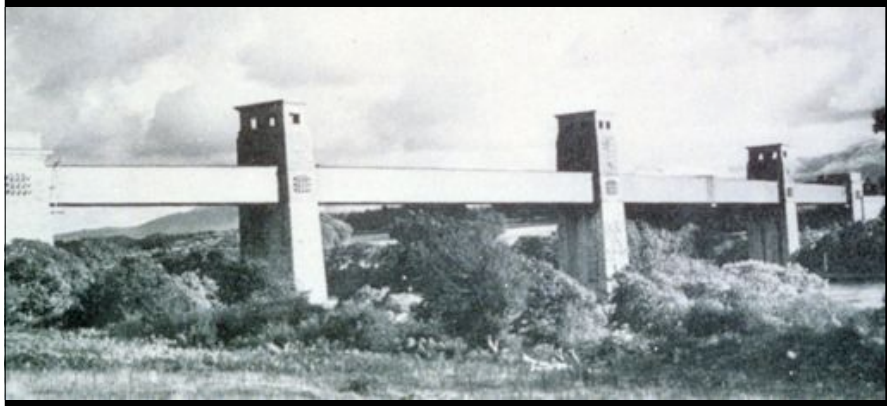

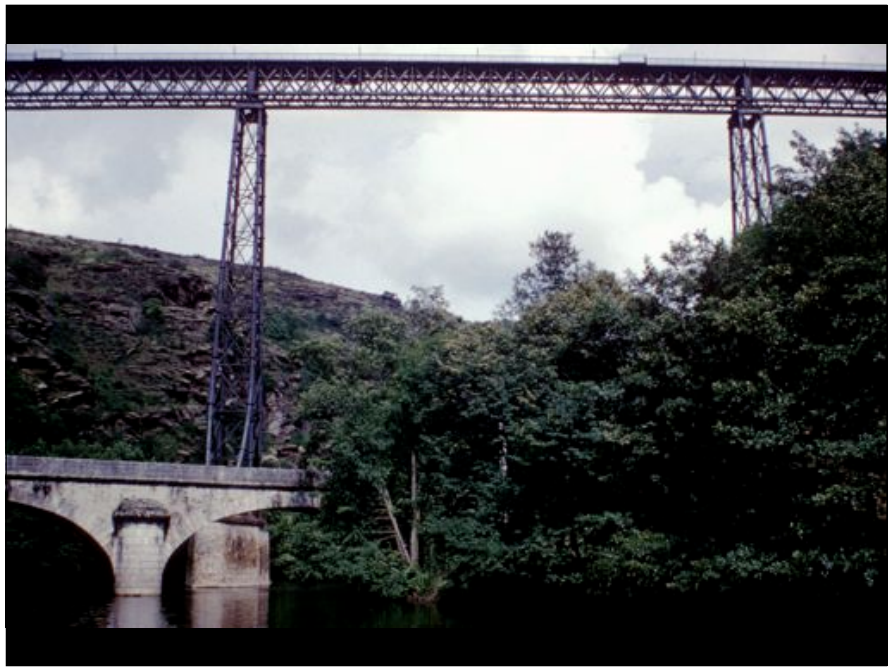

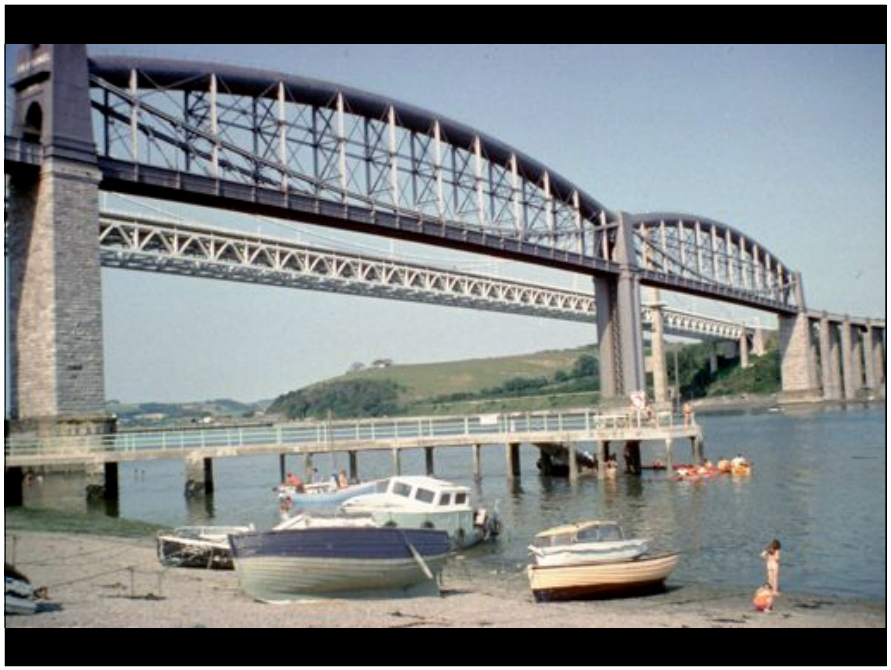

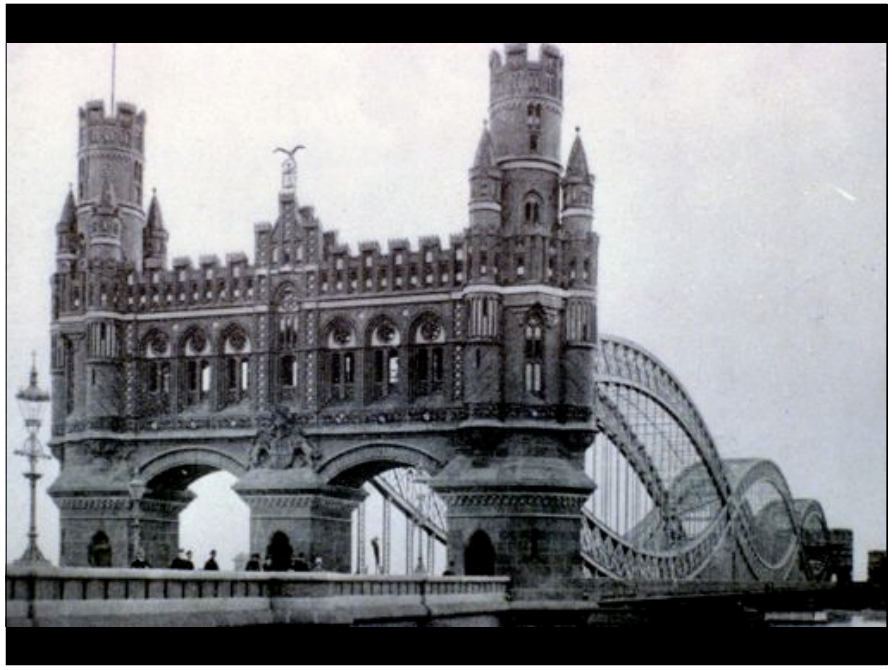

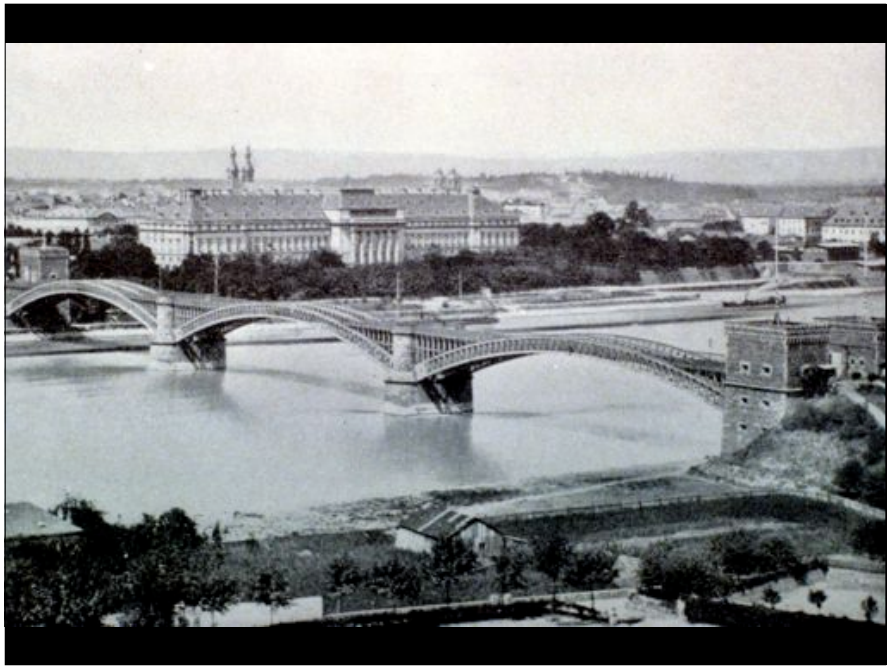

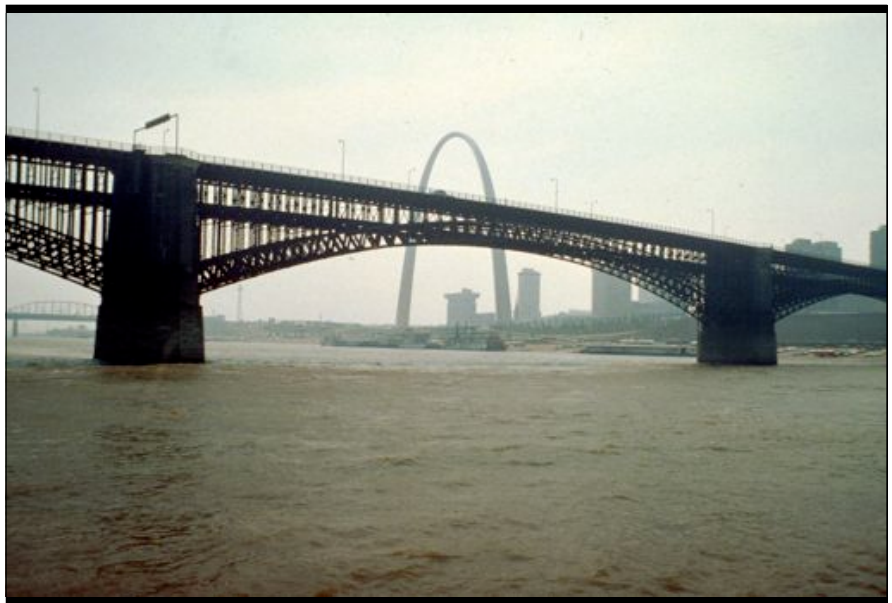

Eads Bridge - steel - 520 feet - 1874

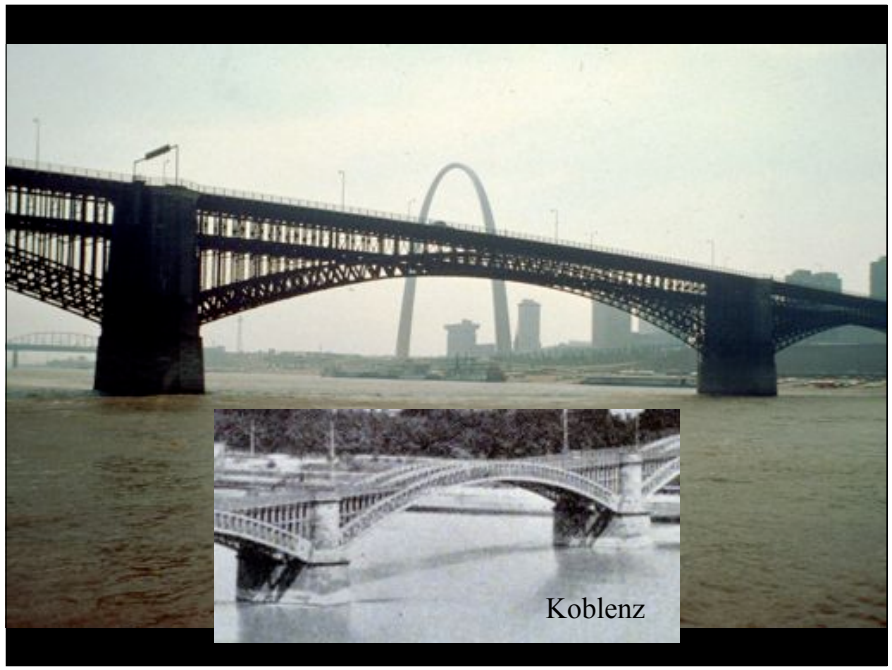

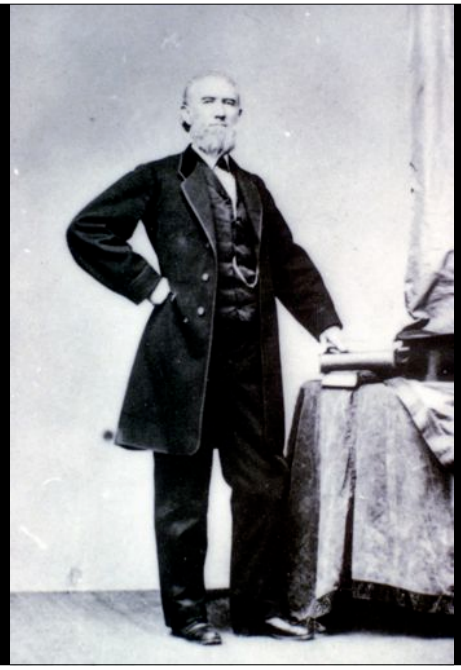

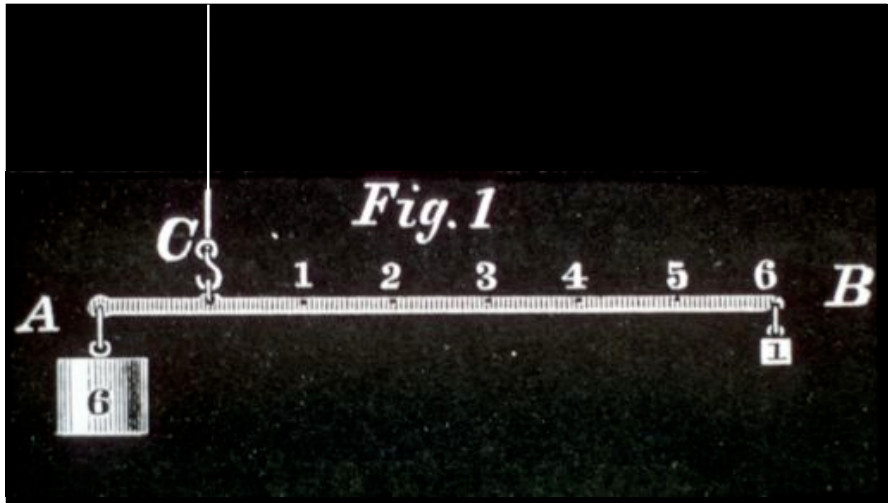

James Buchanan Eads
1820-1887

From a book written by Eads

Q: Why doesn't this tip over?

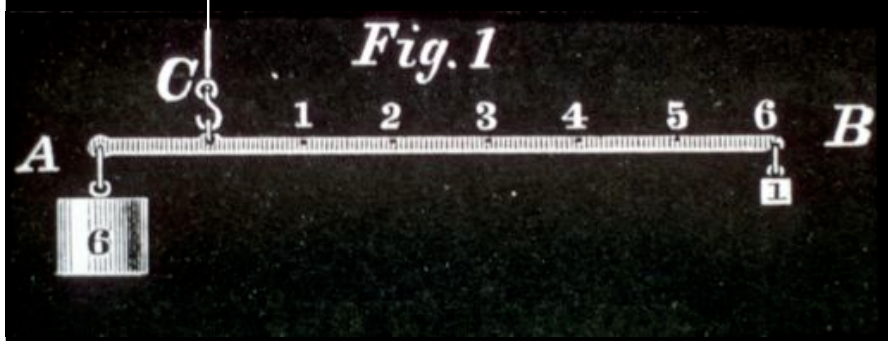

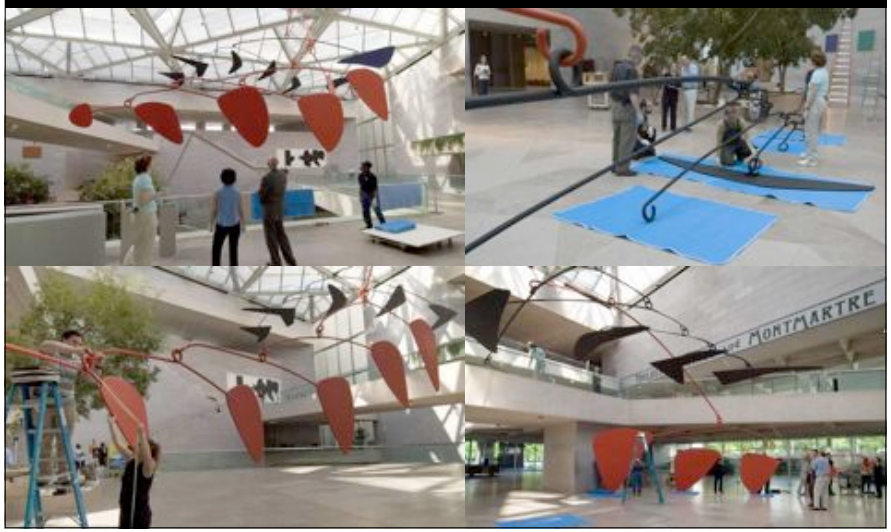

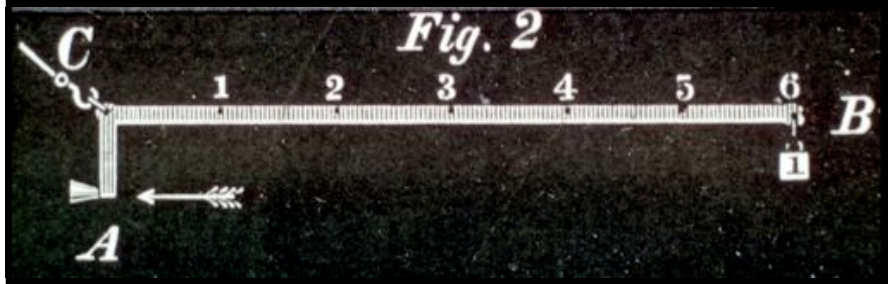

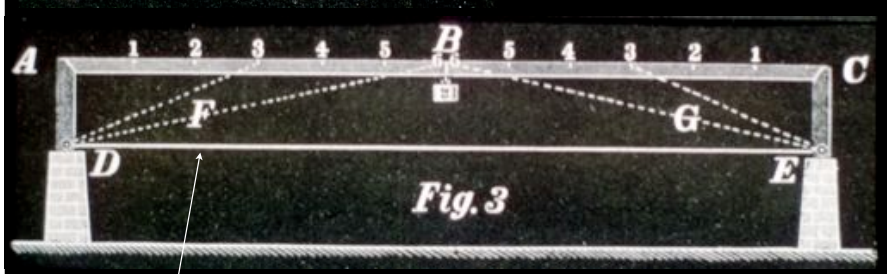

Tension tie provides reaction

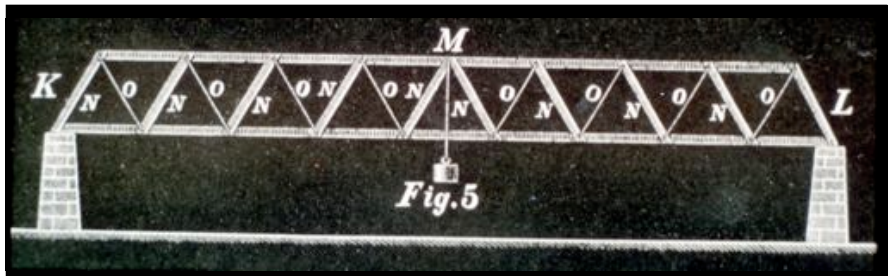

Fig.5

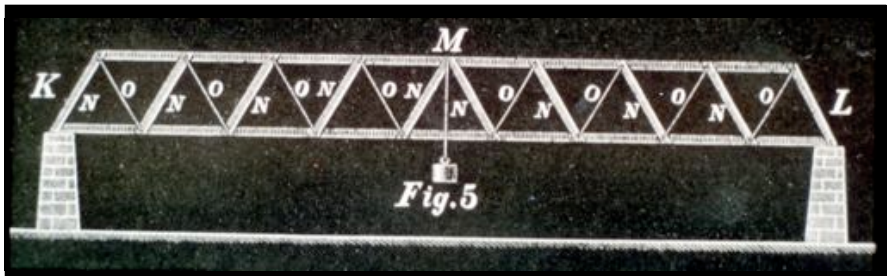

Fig.5

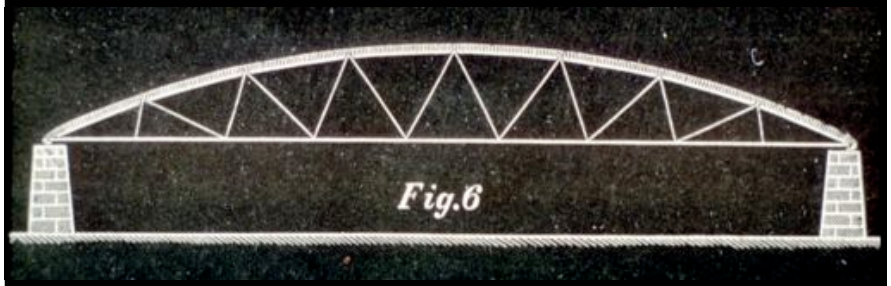

Fig.6

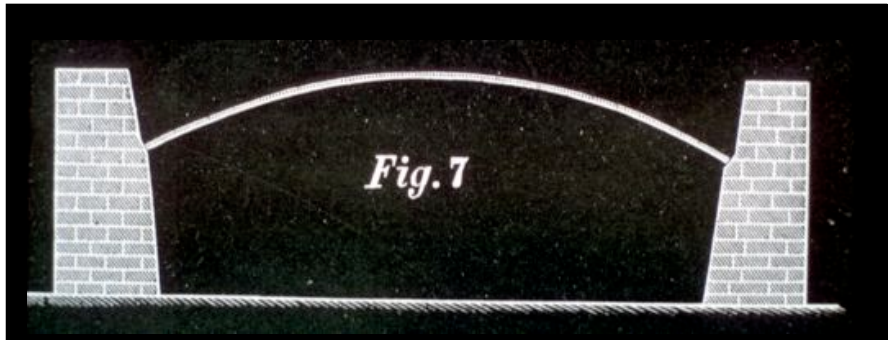

Fig.7

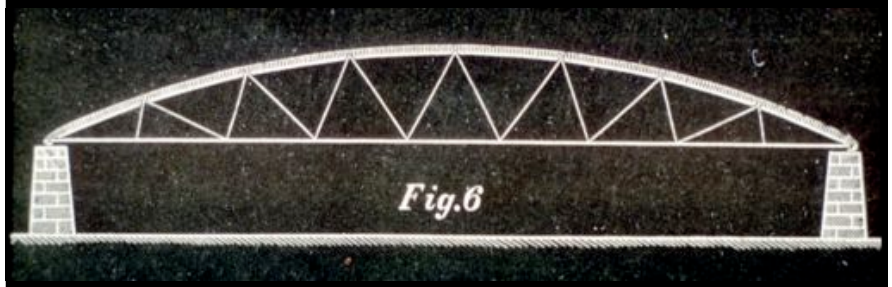

Fig.6

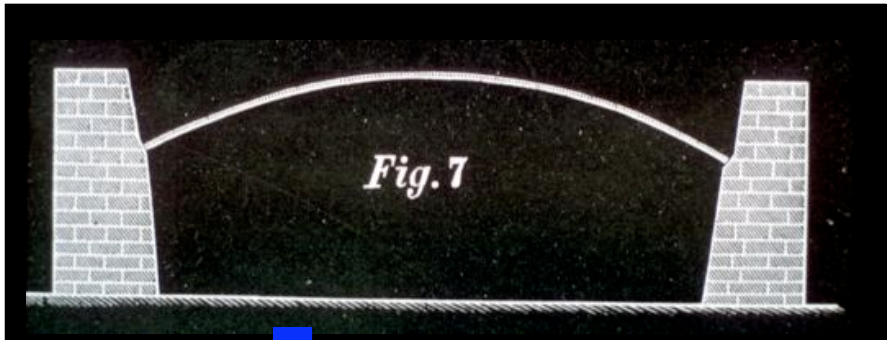

Fig.7

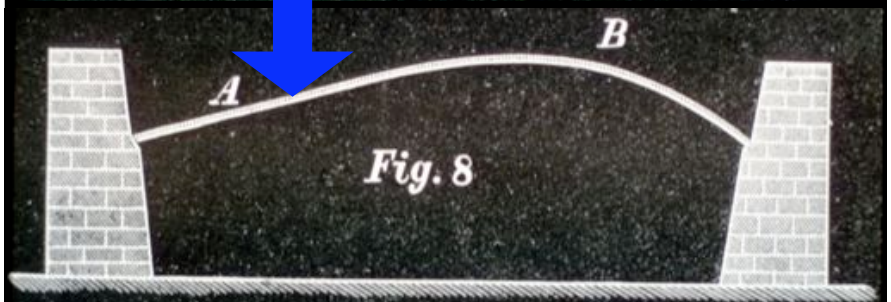

Fig. 8

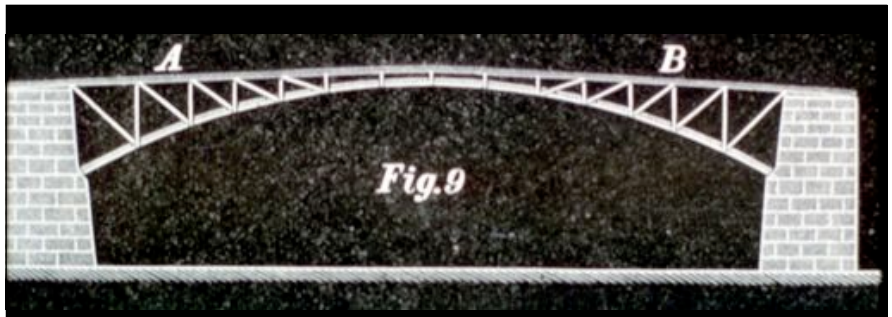

Fig.9

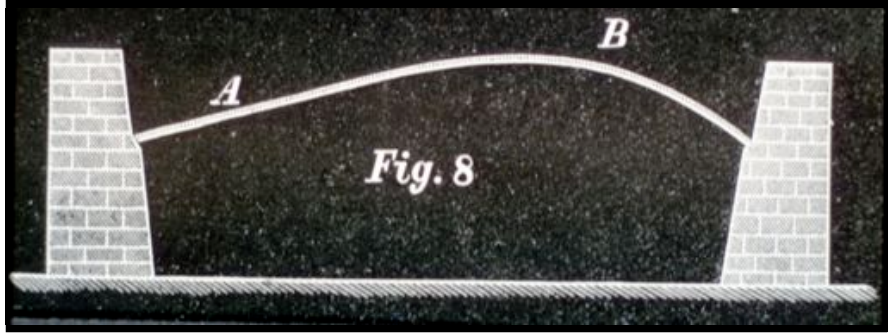

Fig. 8

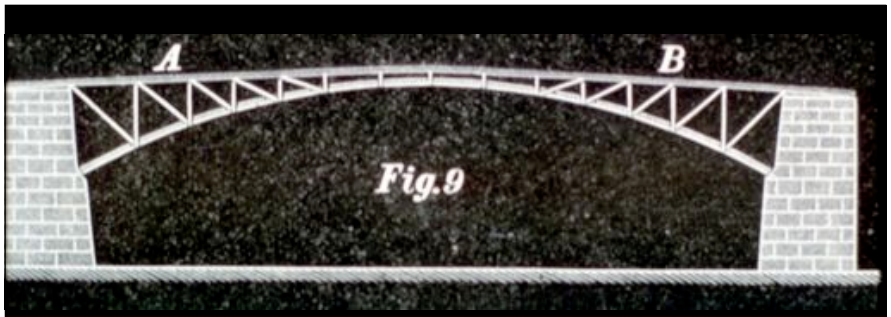

Fig.9

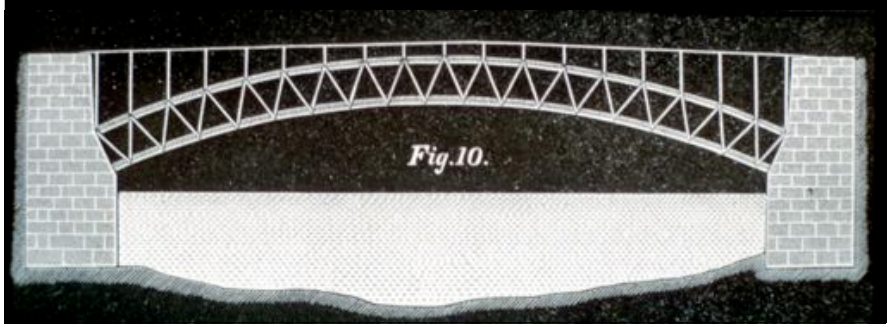

Fig.10.

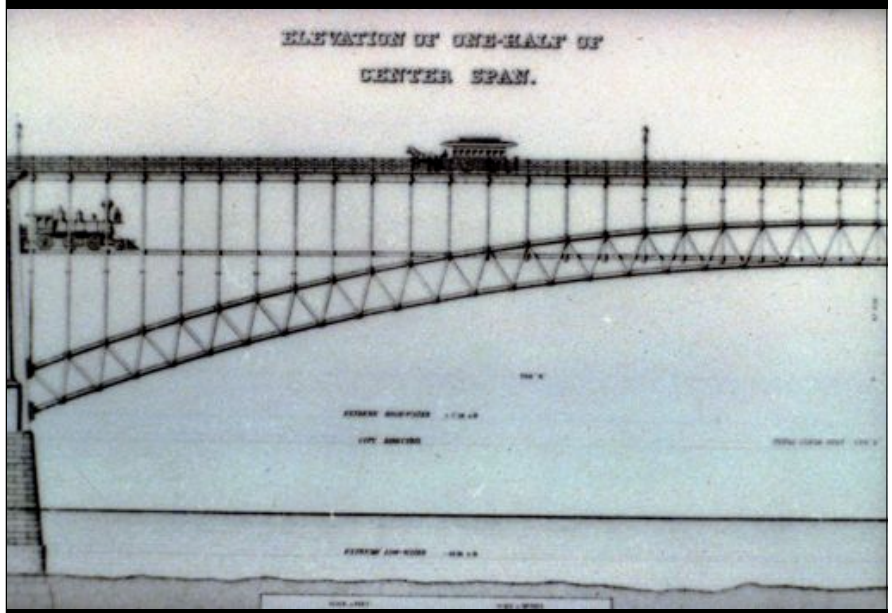

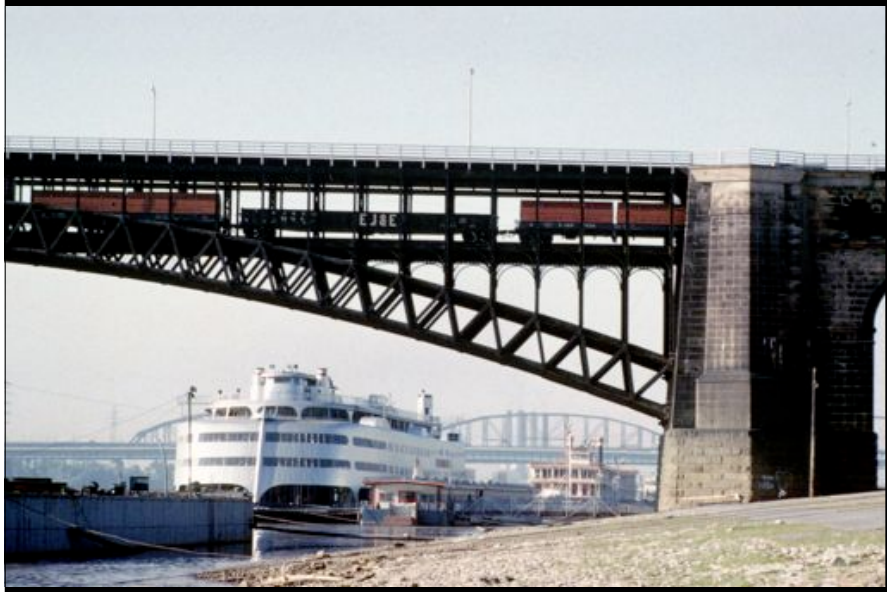

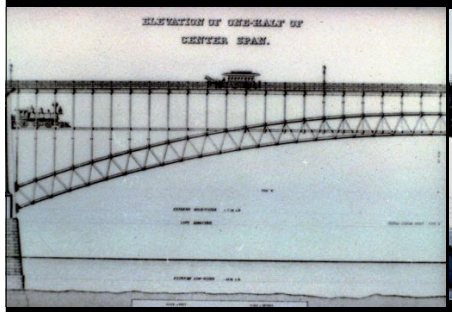

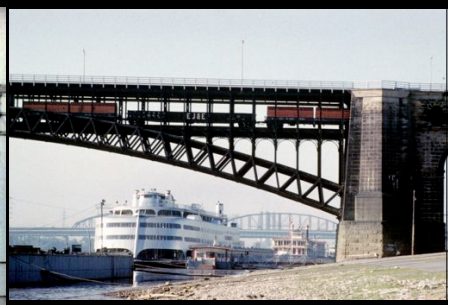

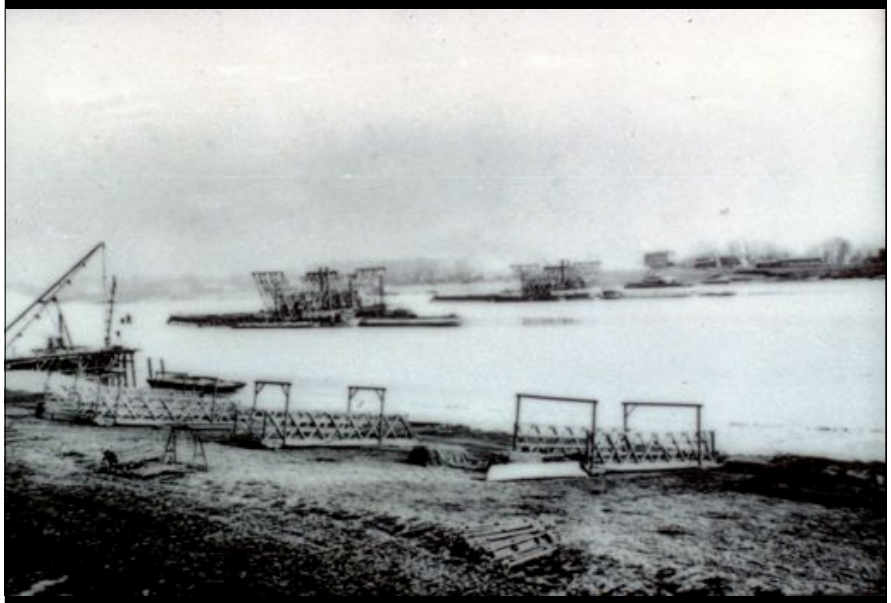

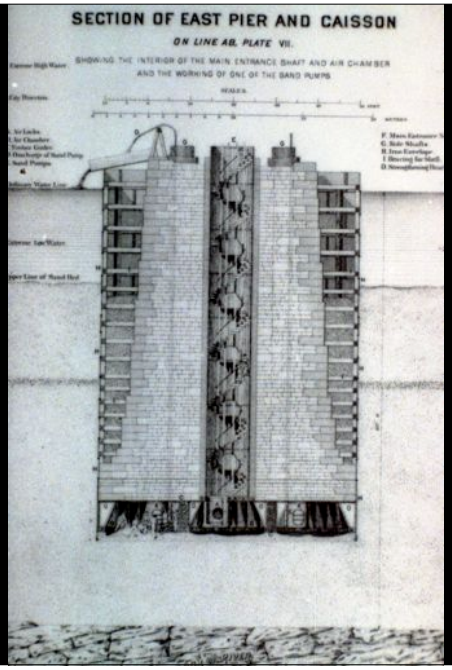

122 feet to bedrock

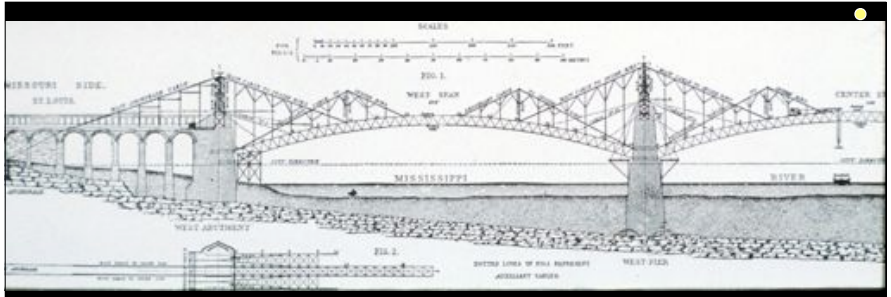

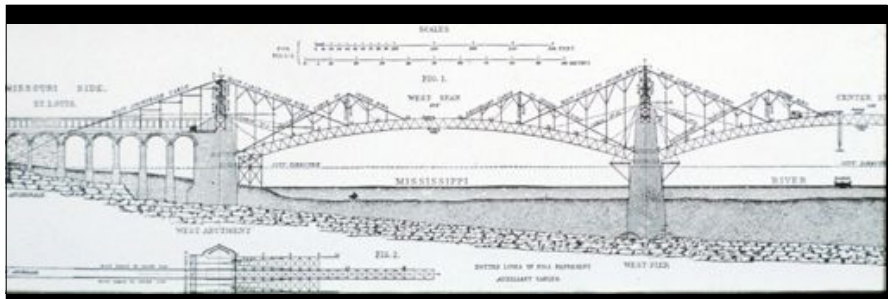
SCALES
FIG. 1.
WEST SPAN
MISSISSIPPI
RIVER
WEST ABUTMENT
FIG. 2.
WEST PIER

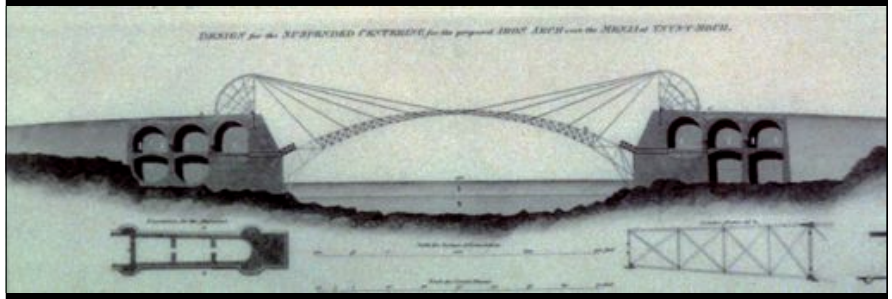

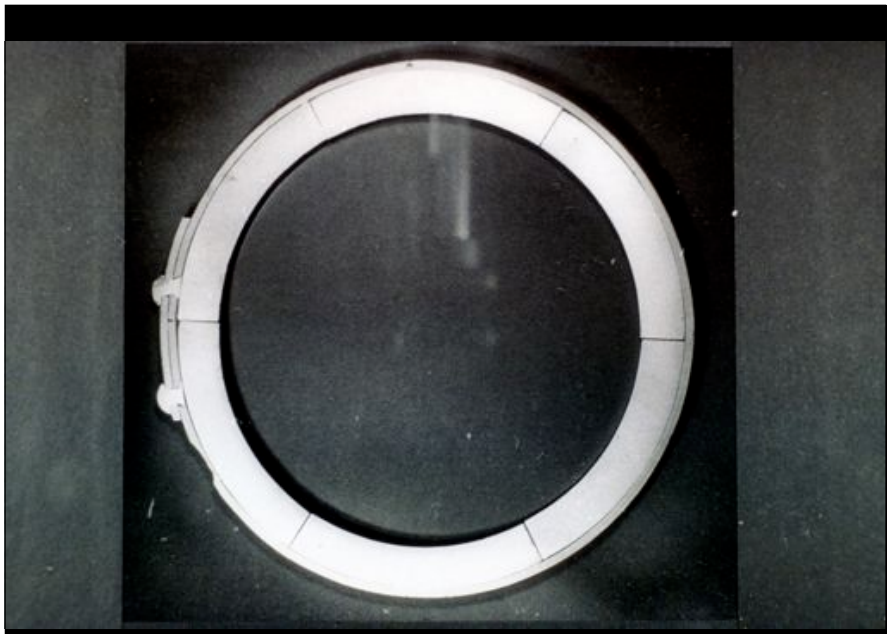

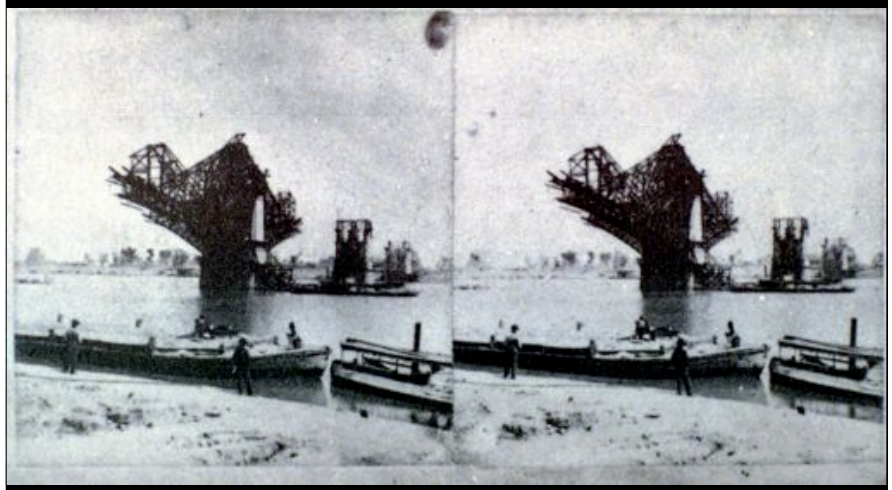

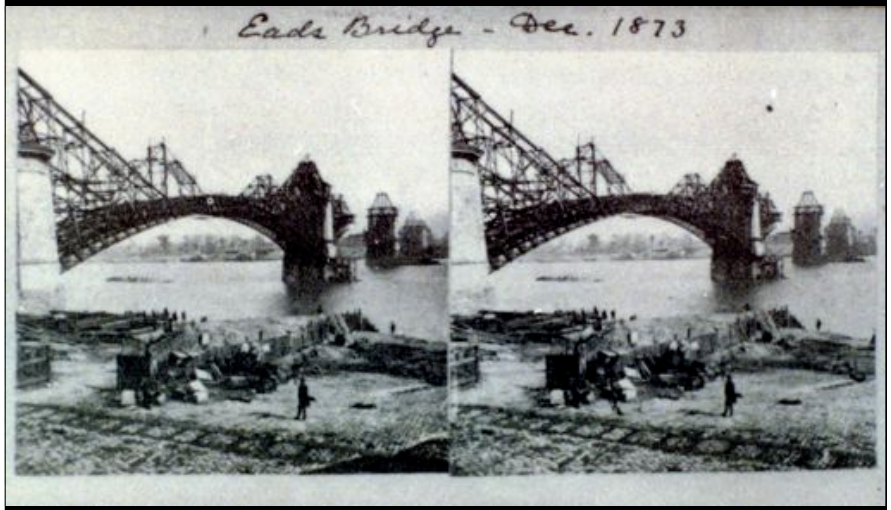
Eads Bridge - Dec. 1873

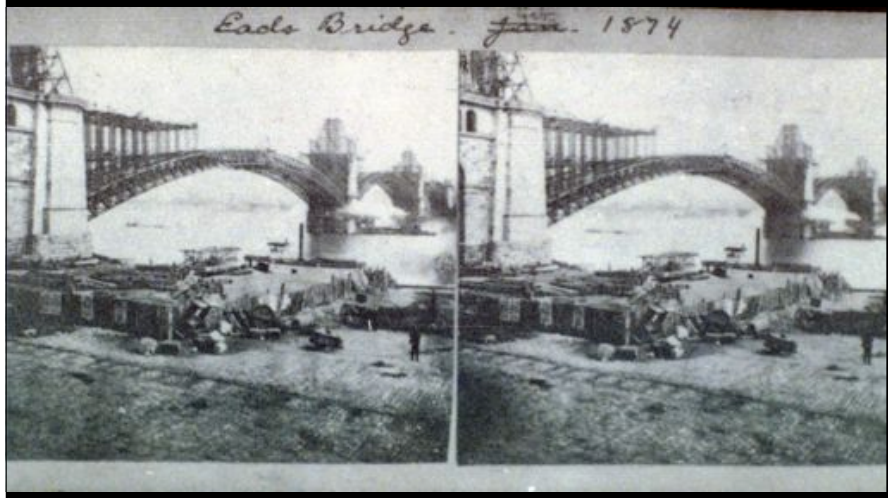
Eads Bridge. 1874

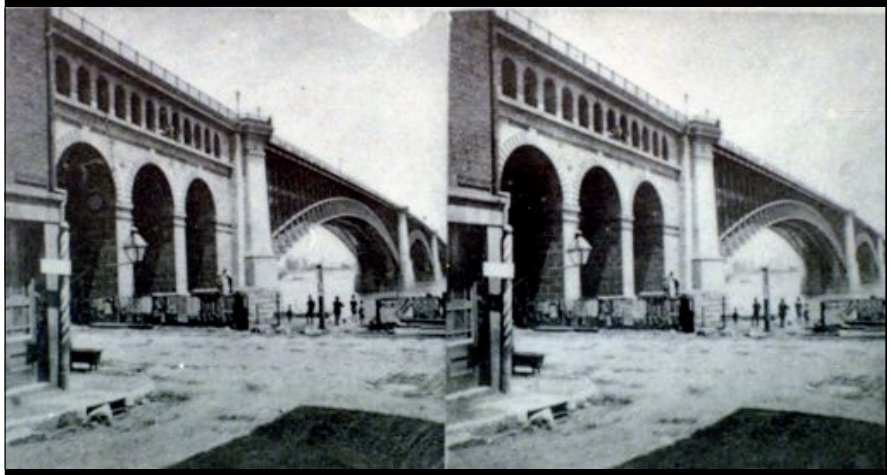

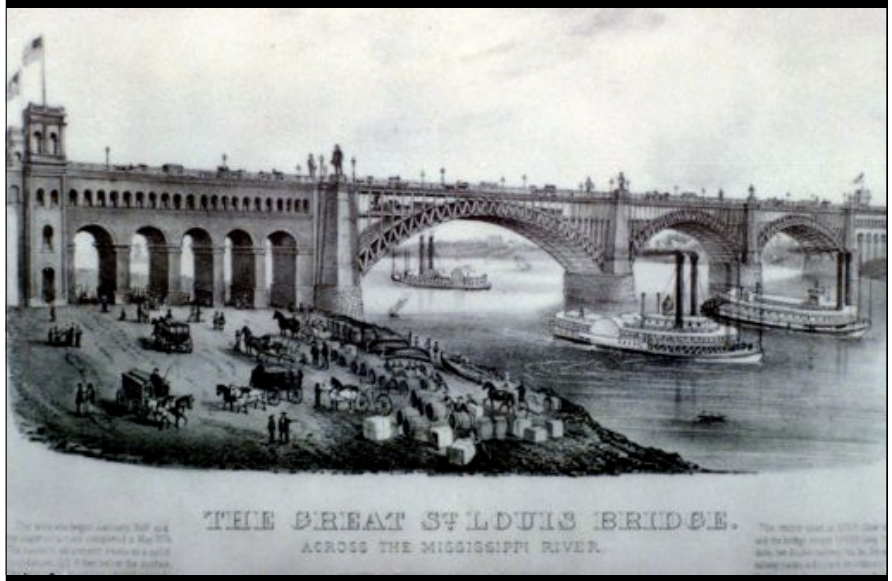
THE GREAT ST LOUIS BRIDGE.
ACROSS THE MISSISSIPPI RIVER.

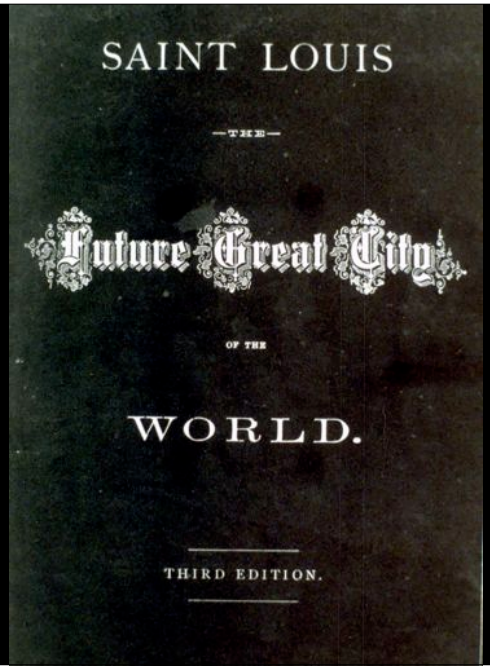
SAINT LOUIS
—THE—
Future Great City
OF THE
WORLD.
THIRD EDITION.

1871

Population of St. Louis in 1870, per United States census						312,963
Population increased at the rate of 10 per cent per annum to 1880						811,742
"	"	"	9	"	"	1890 1,917,571
"	"	"	6	"	"	1900 3,464,079
"	"	"	4	"	"	1910 5,083,297
"	"	"	3	"	"	1920 6,831,502
"	"	"	3	"	"	1930 9,180,967
"	"	"	2	"	"	1940 11,192,633
"	"	"	2	"	"	1950 13,643,757
"	"	"	1	"	"	1960 15,071,194
"	"	"	1	"	"	1970 16,647,941

2002 population of the metropolitan area is 2,600,000

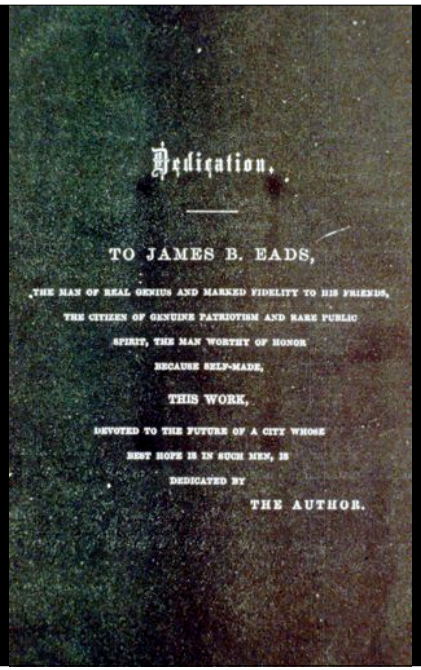

Dedication.

TO JAMES B. EADS,

THE MAN OF REAL GENIUS AND MARKED FIDELITY TO HIS FRIENDS,
THE CITIZEN OF GENUINE PATRIOTISM AND RARE PUBLIC
SPIRIT, THE MAN WORTHY OF HONOR
BECAUSE SELF-MADE,

THIS WORK,

DEVOTED TO THE FUTURE OF A CITY WHOSE
BEST HOPE IS IN SUCH MEN, IS
DEDICATED BY

THE AUTHOR.

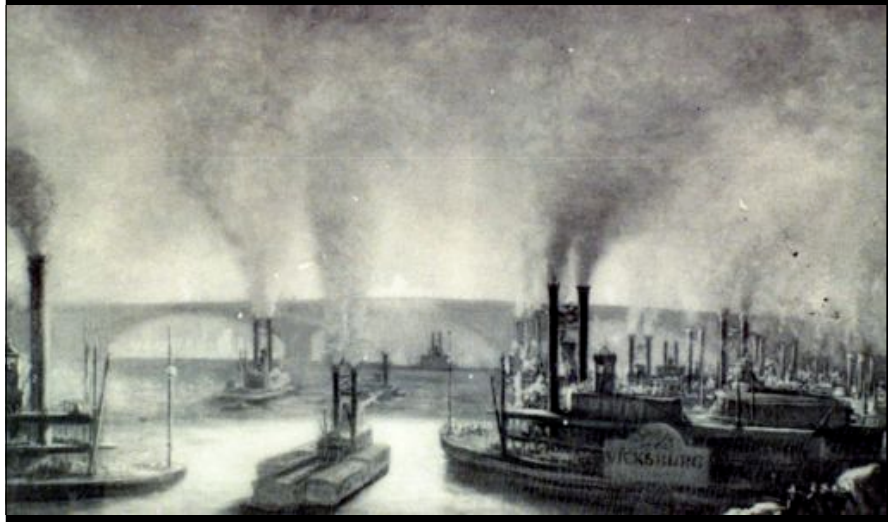

July 4, 1874

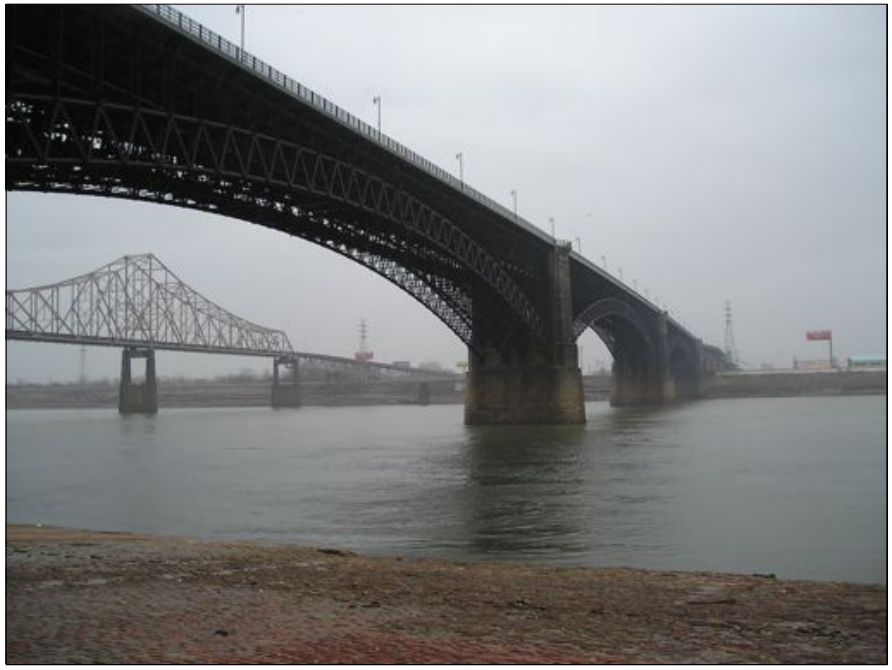

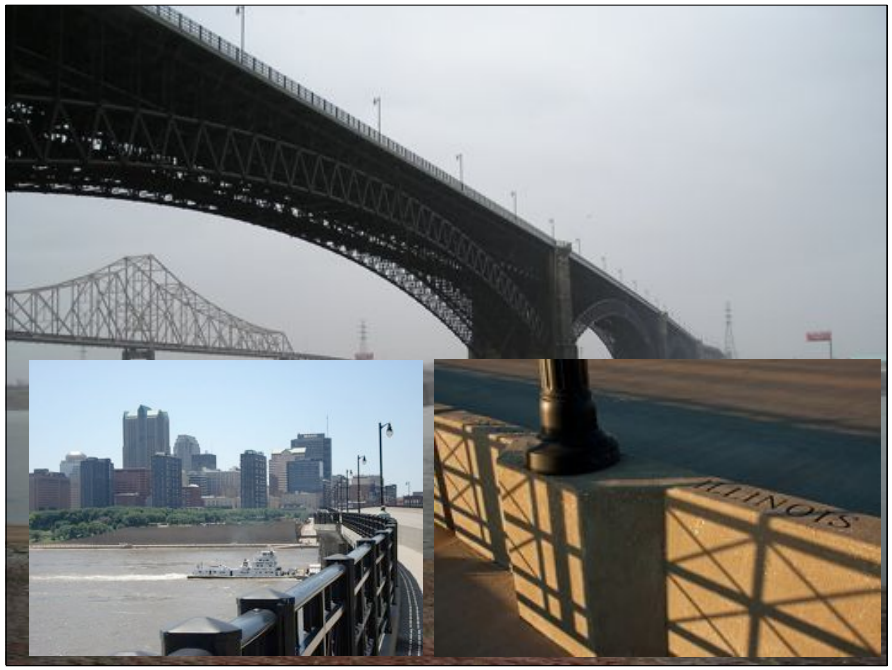

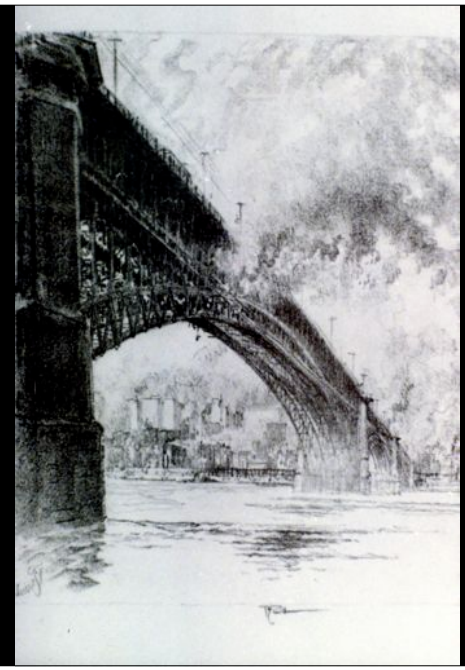

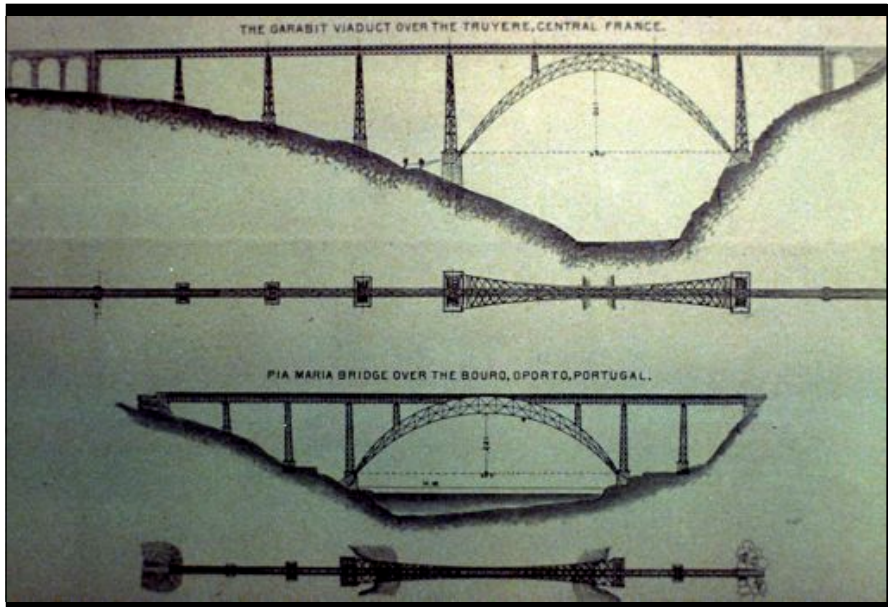

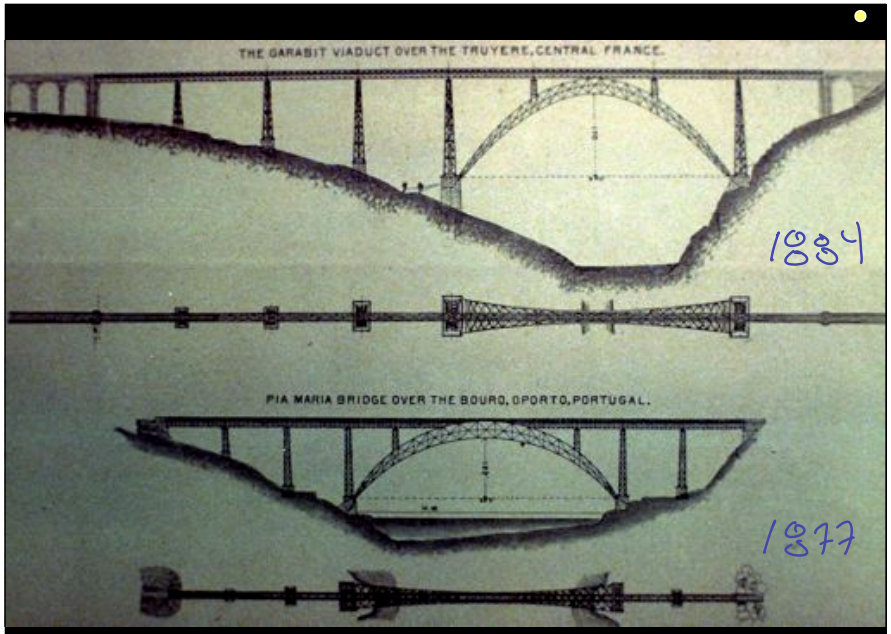

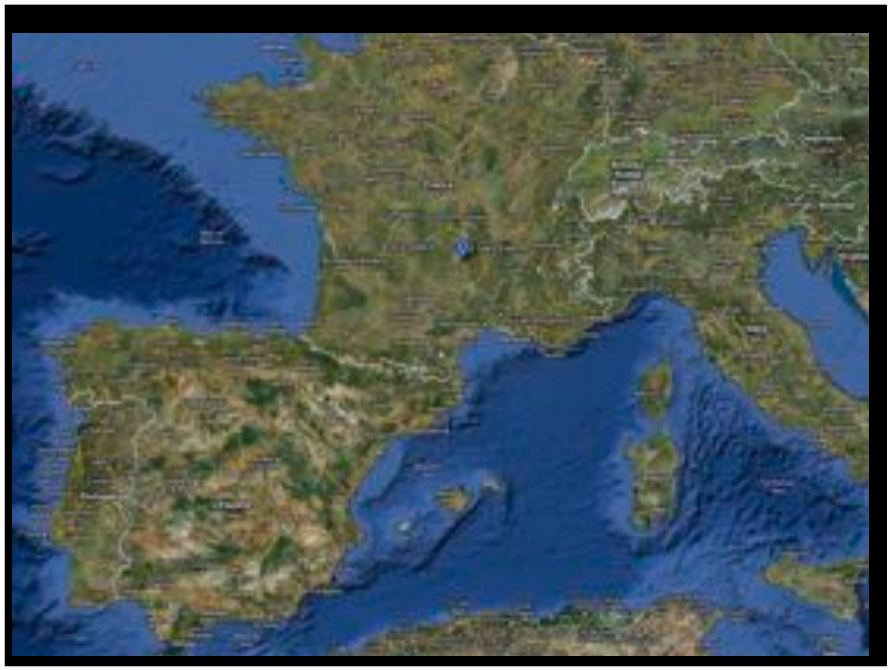

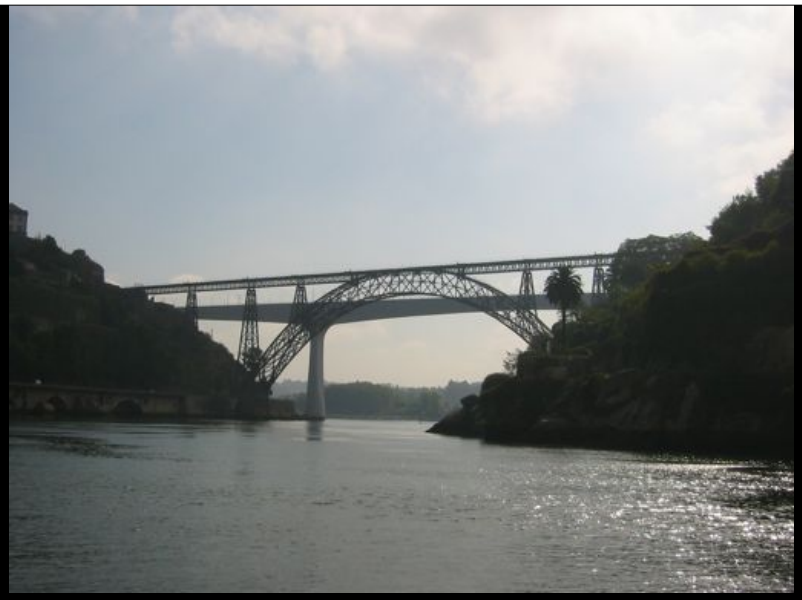

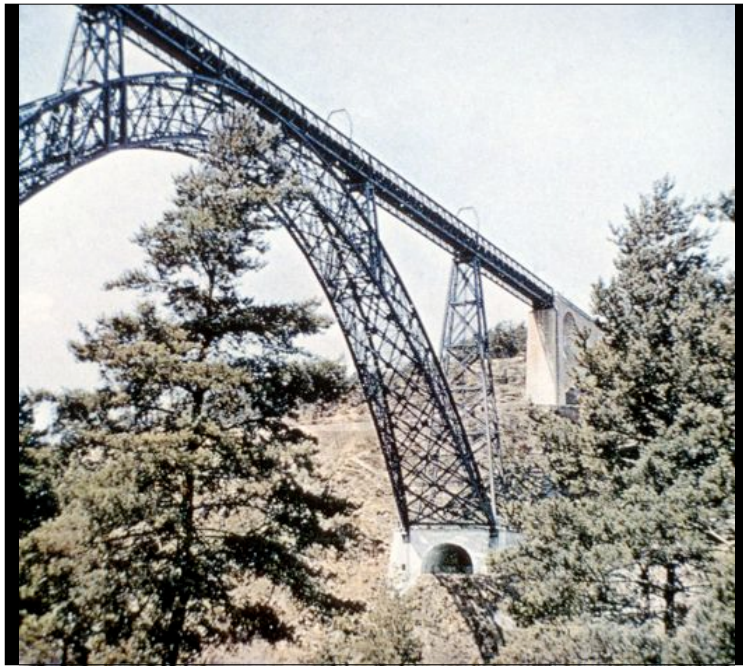

Can you identify differences?

Garabit
Viaduct
1884
540 feet

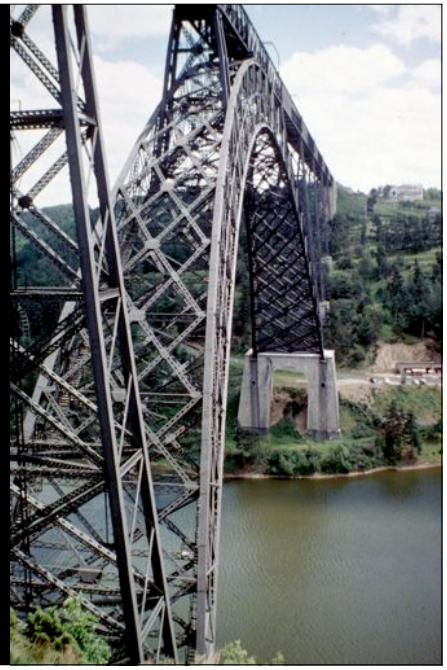

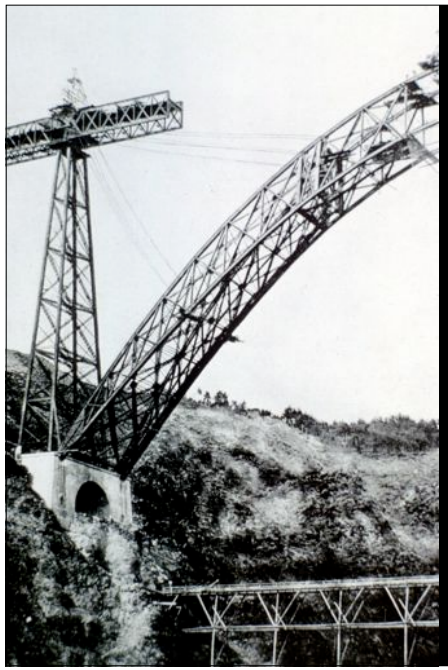

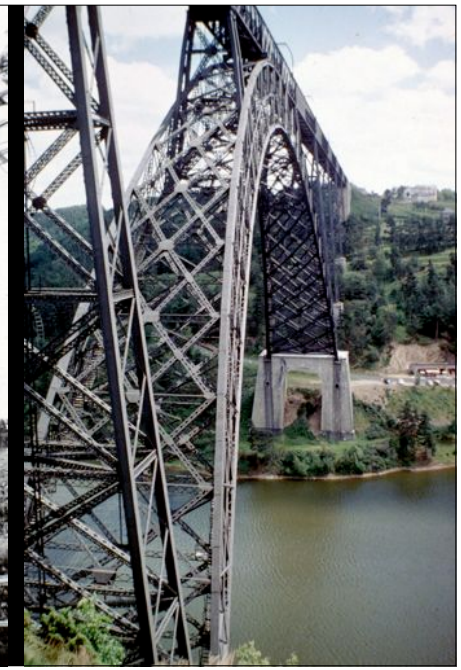

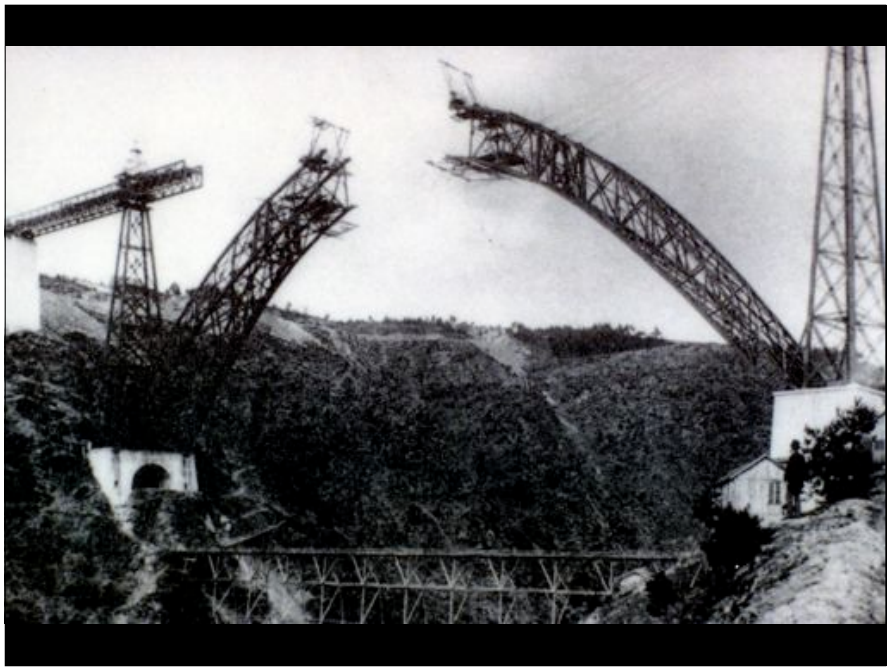

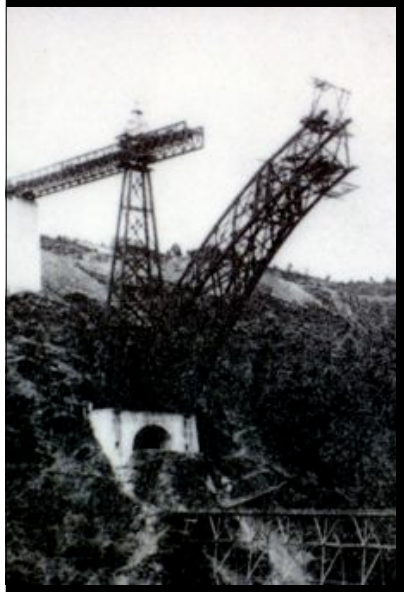

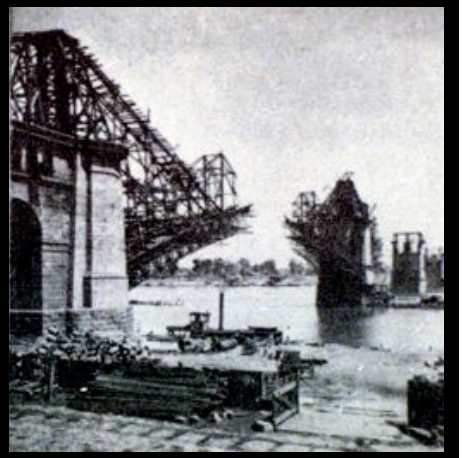

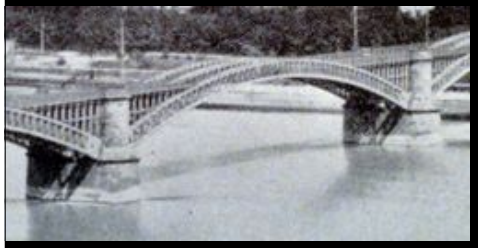

Koblenz

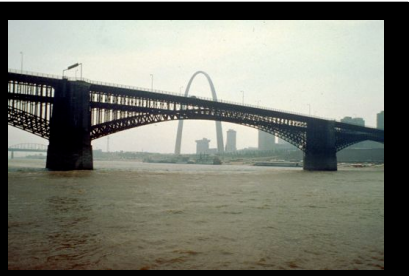

Eads

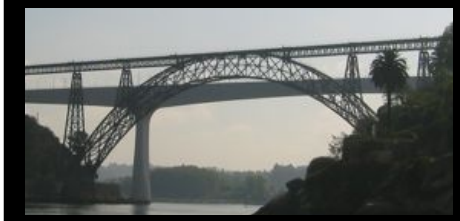

Pia Maria

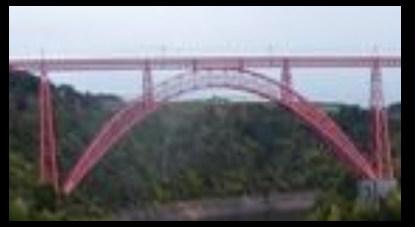

Garabit

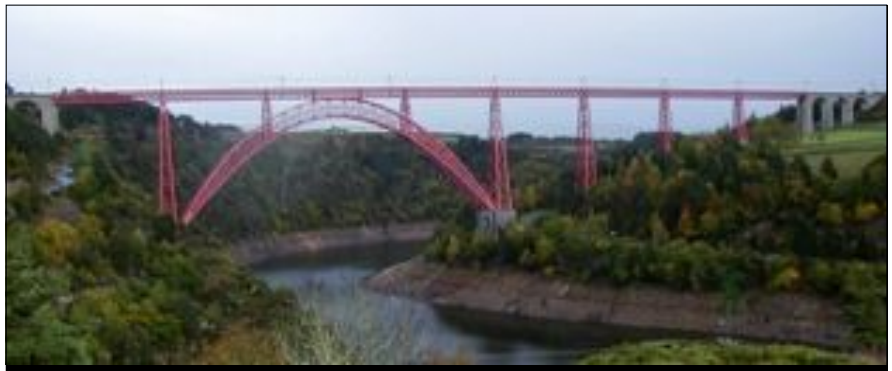

http://www.structurae.de/en/photos/img3815.php
Garabit Viaduct.
Photo by Jacques Mossot

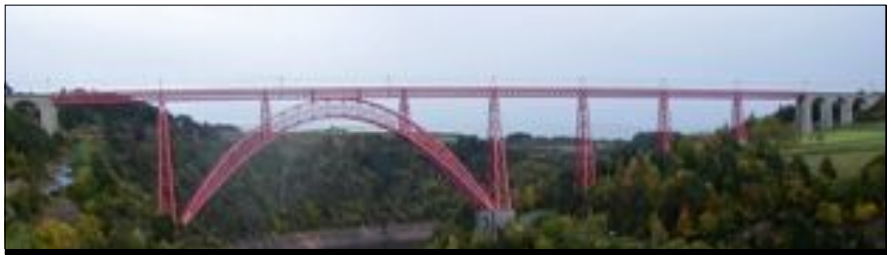

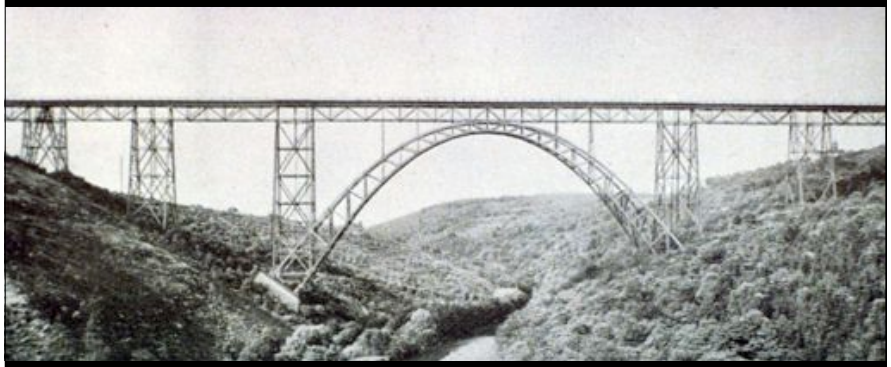

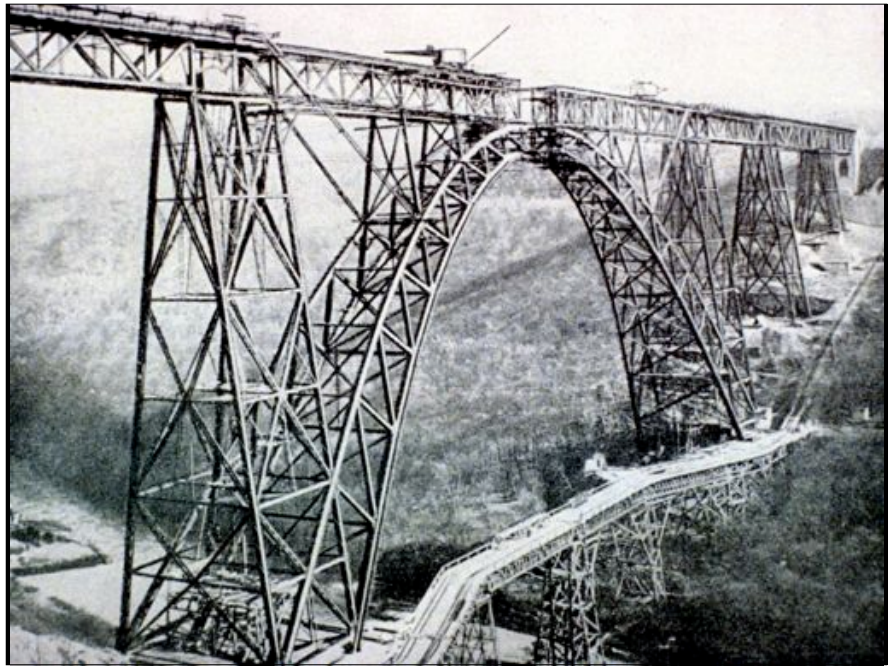

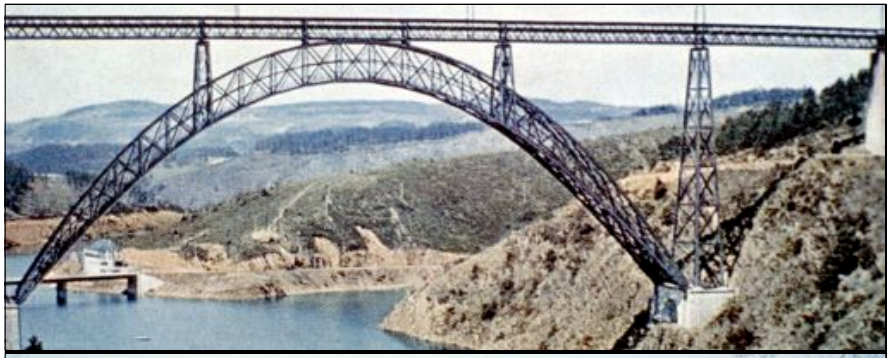

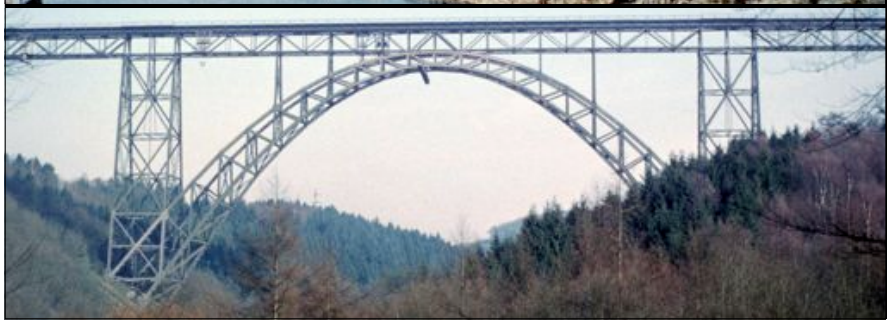

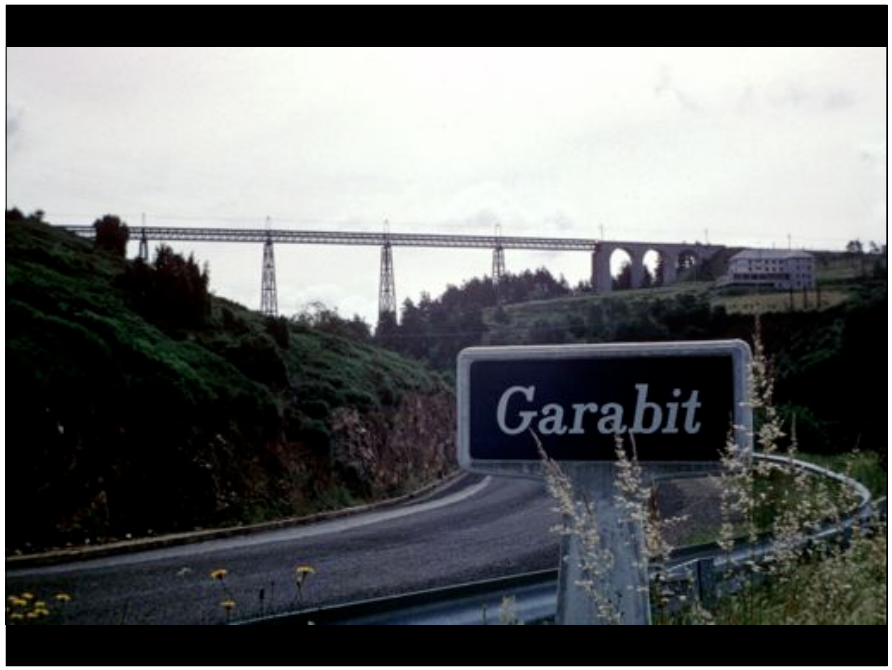
Garabit

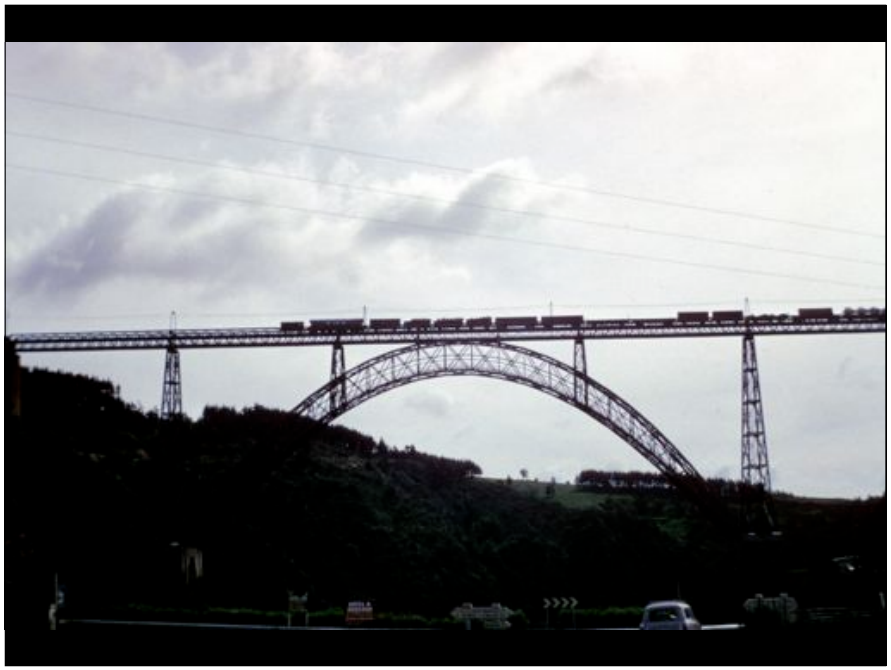

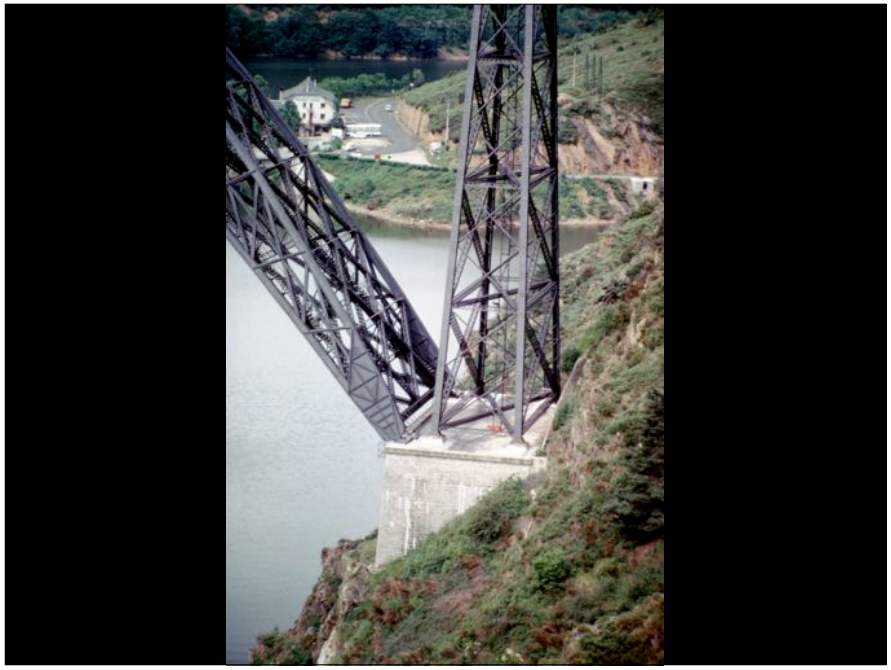

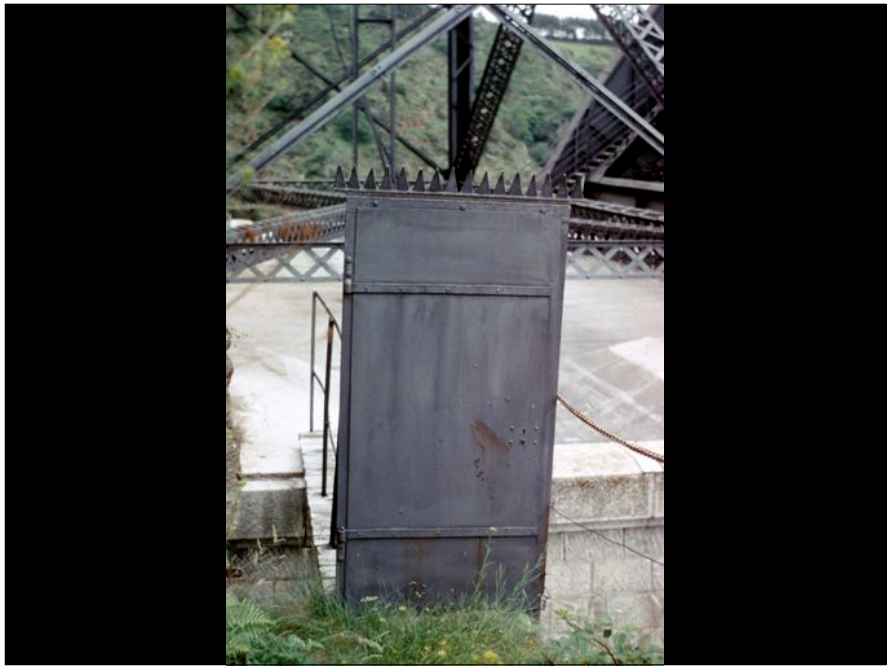

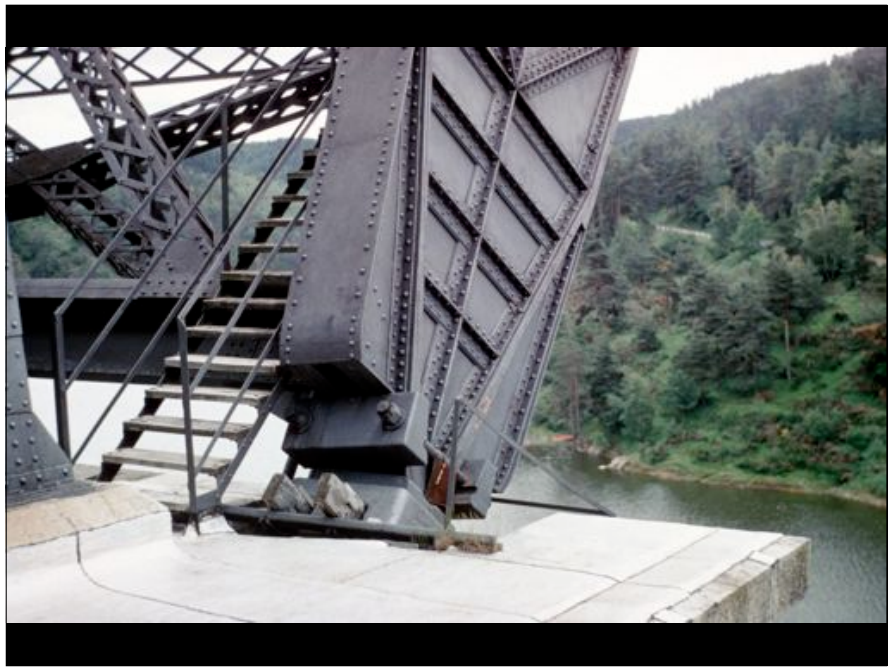

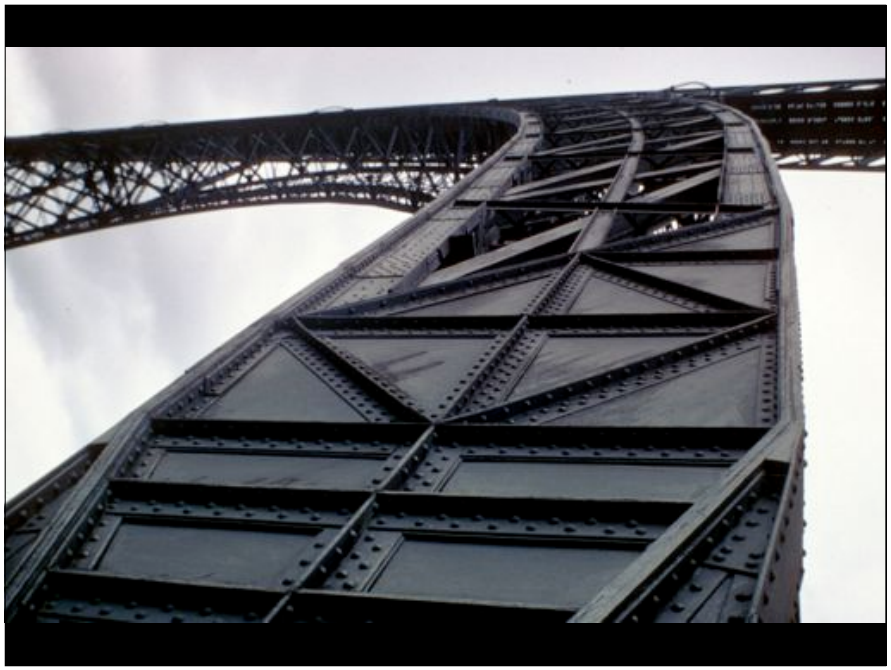

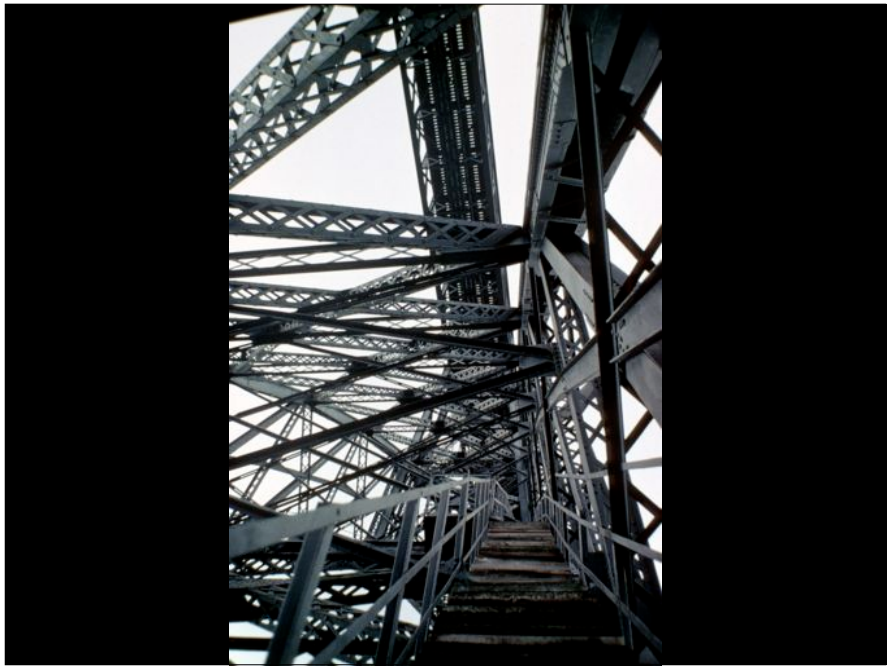

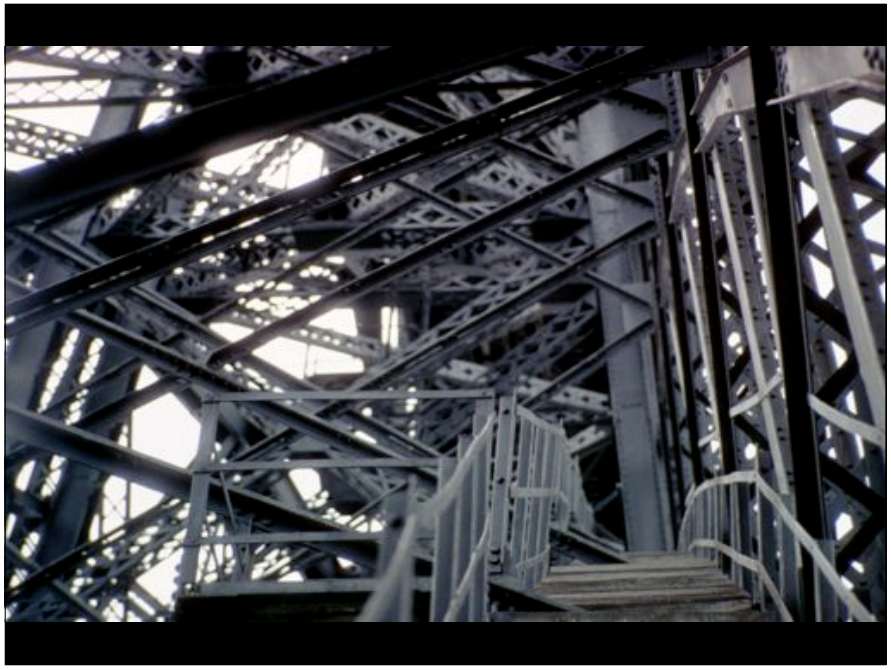

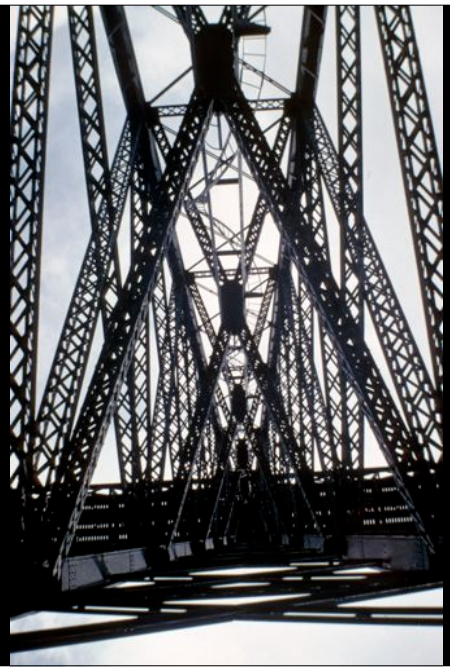

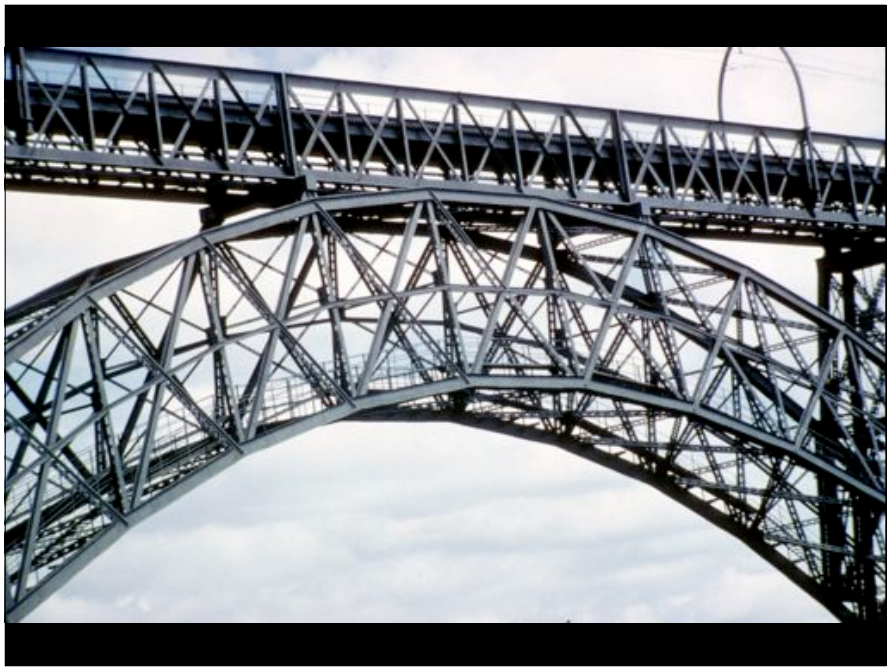

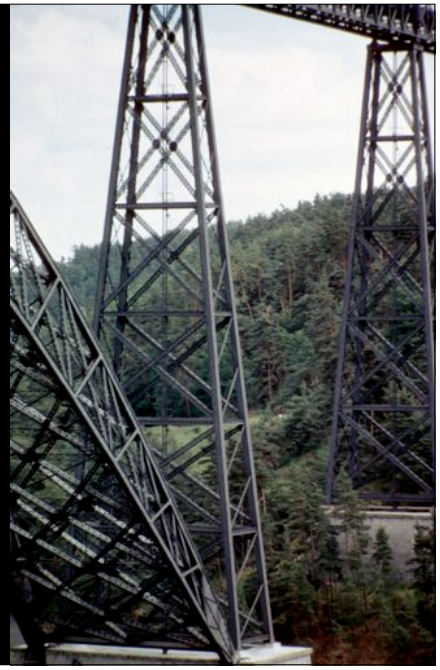

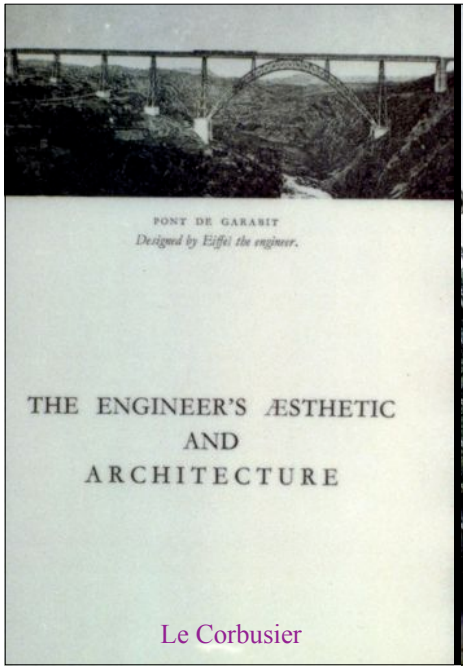
PONT DE GARABIT
Designed by Eiffel the engineer.
THE ENGINEER'S ÆSTHETIC
AND
ARCHITECTURE
Le Corbusier

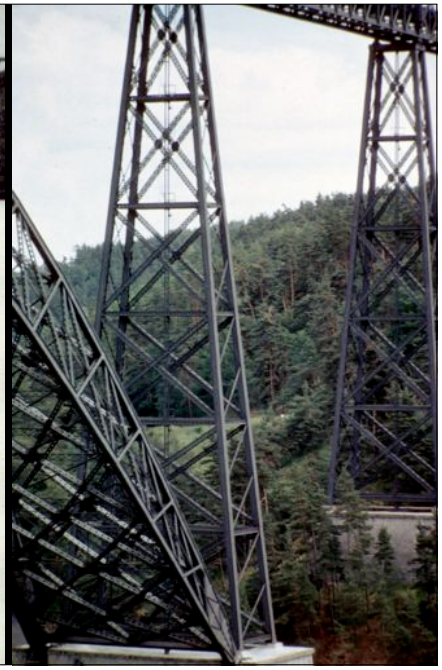

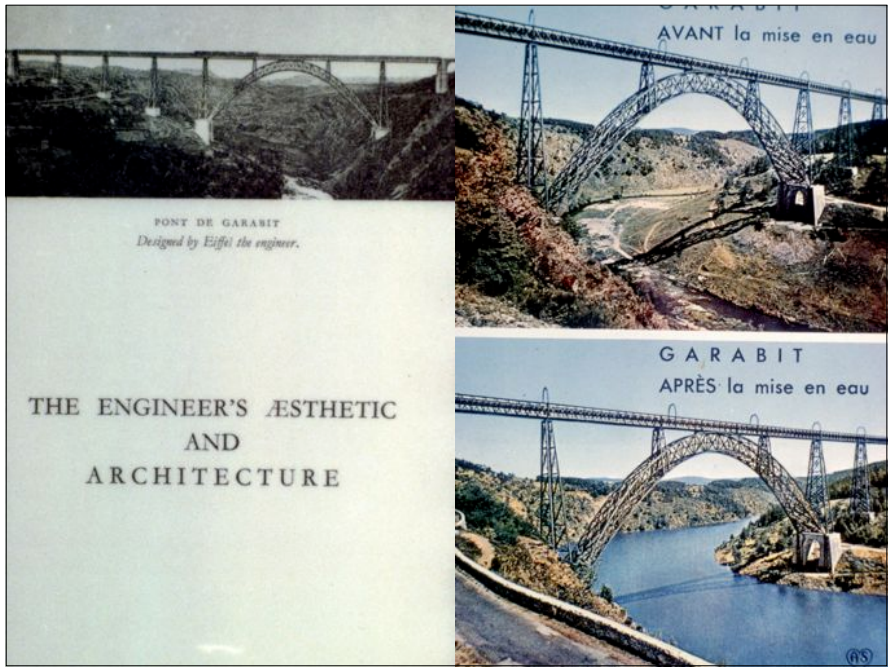

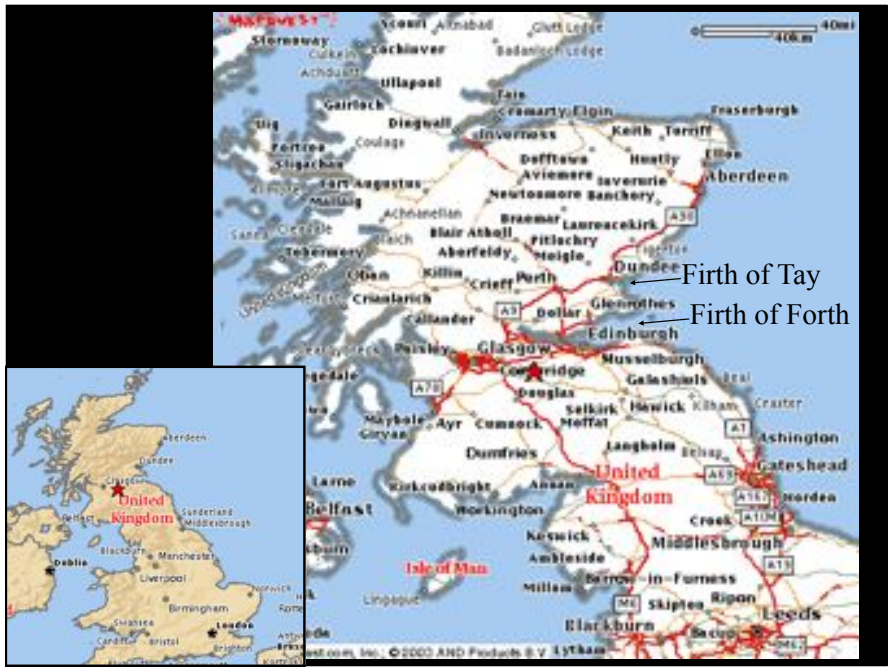

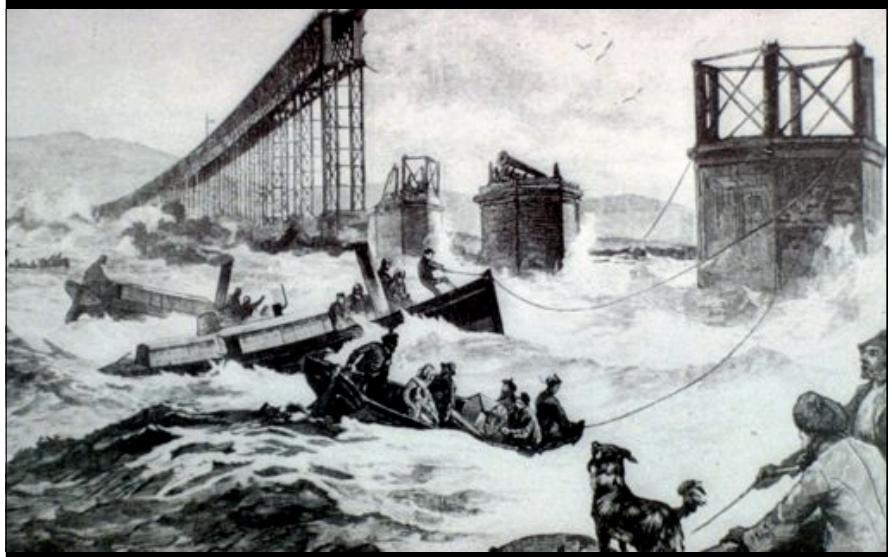

Court of inquiry proceedings, for Sir Thomas Bouch

re: collapse of the Firth of Tay Br.

Q: Sir Thomas, did you in designing this bridge, make any allowance at all for wind pressure?

A: Not specially.

Q: You made no allowance?

A: Not specially.

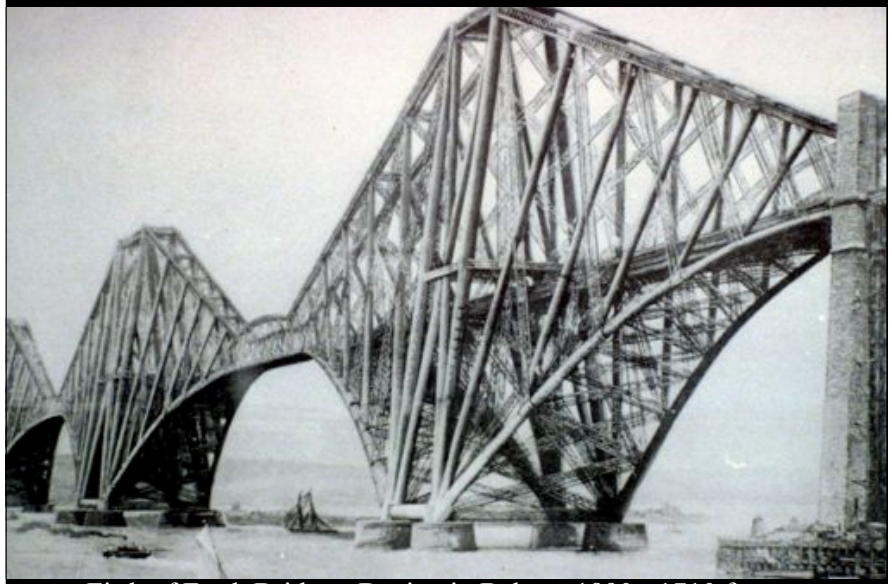

Firth of Forth Bridge - Benjamin Baker - 1890 - 1710 feet

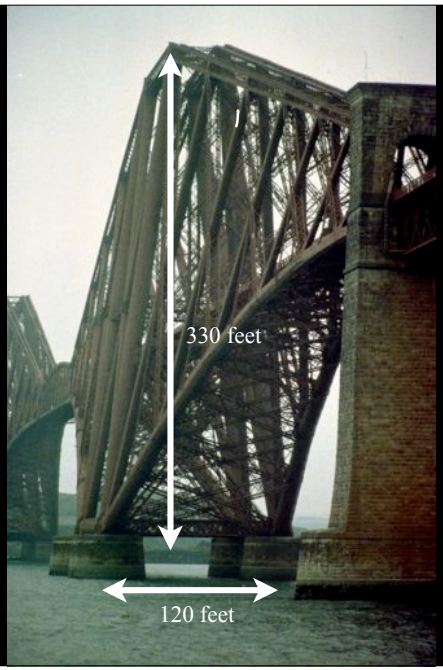

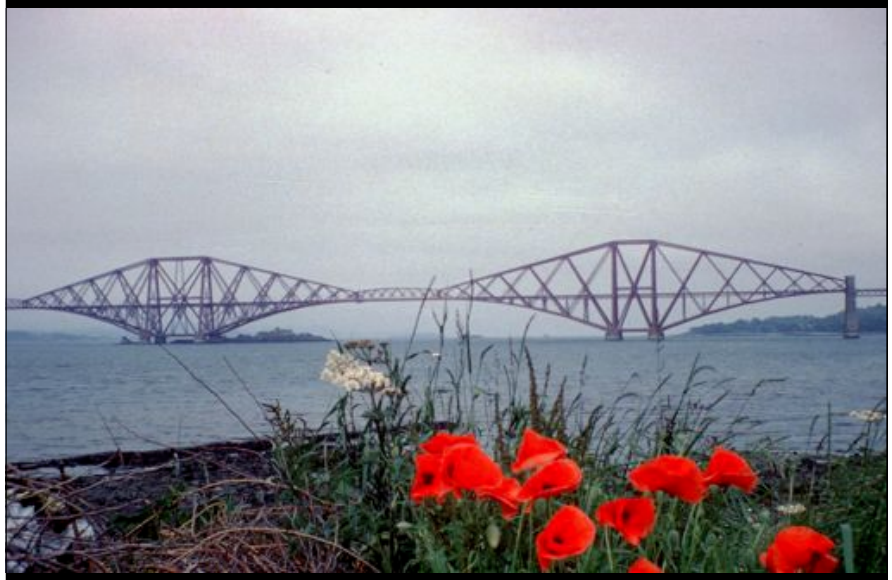

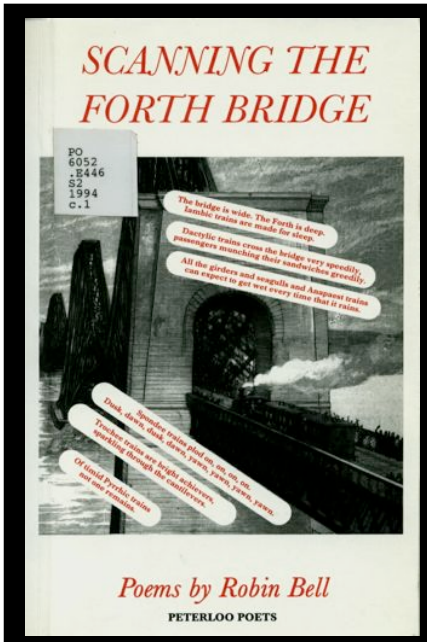

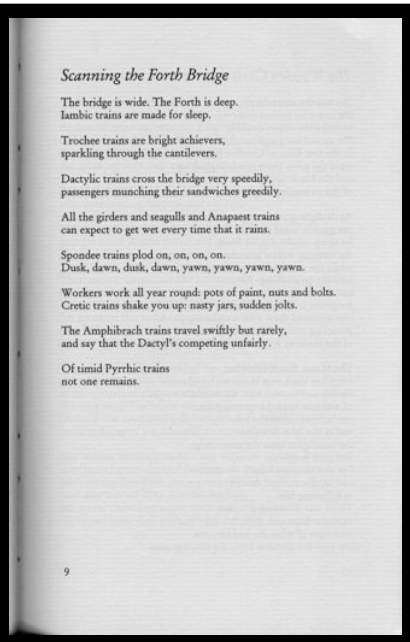

Scanning the Forth Bridge

The bridge is wide. The Forth is deep.
Iambic trains are made for sleep.

Trochee trains are bright achievers,
sparkling through the cantilevers.

Dactylic trains cross the bridge very speedily,
passengers munching their sandwiches greedily.

All the girders and seagulls and Anapaest trains
can expect to get wet every time that it rains.

Spondee trains plod on, on, on, on.
Dusk, dawn, dusk, dawn, yawn, yawn, yawn, yawn.

Workers work all year round: pots of paint, nuts and bolts.
Cretic trains shake you up: nasty jars, sudden jolts.

The Amphibrach trains travel swiftly but rarely,
and say that the Dactyl's competing unfairly.

Of timid Pyrrhic trains
not one remains.

9

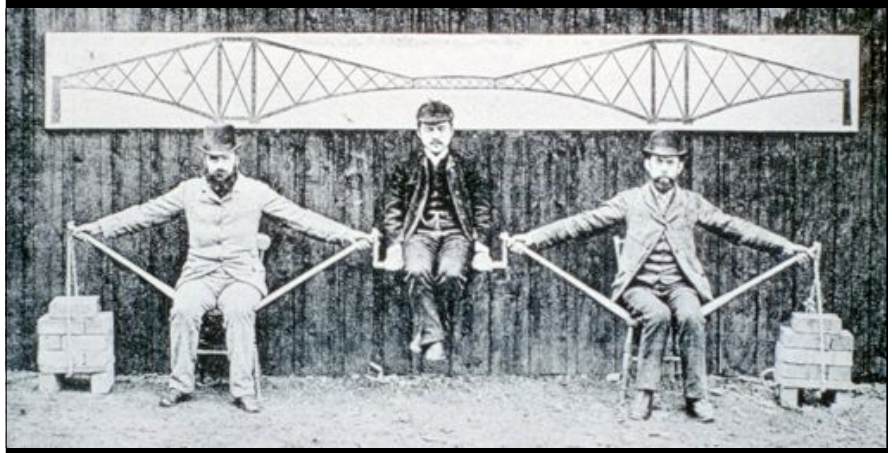

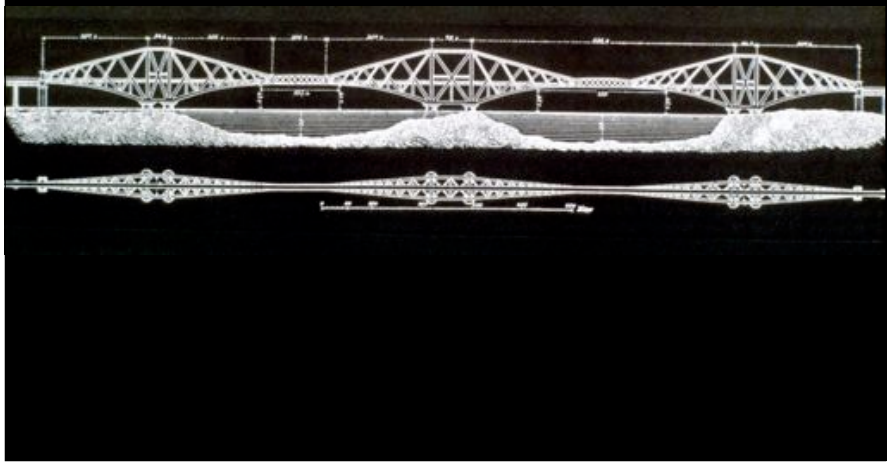

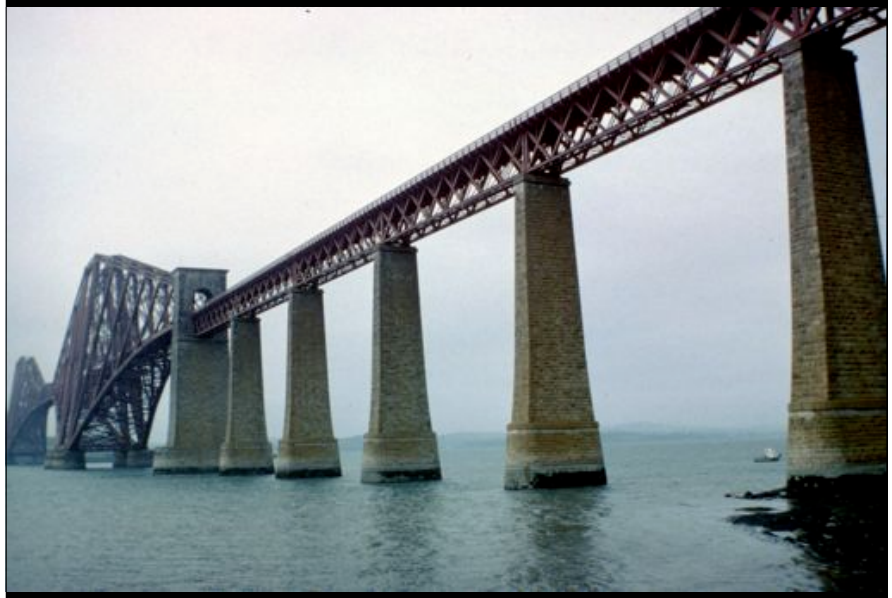

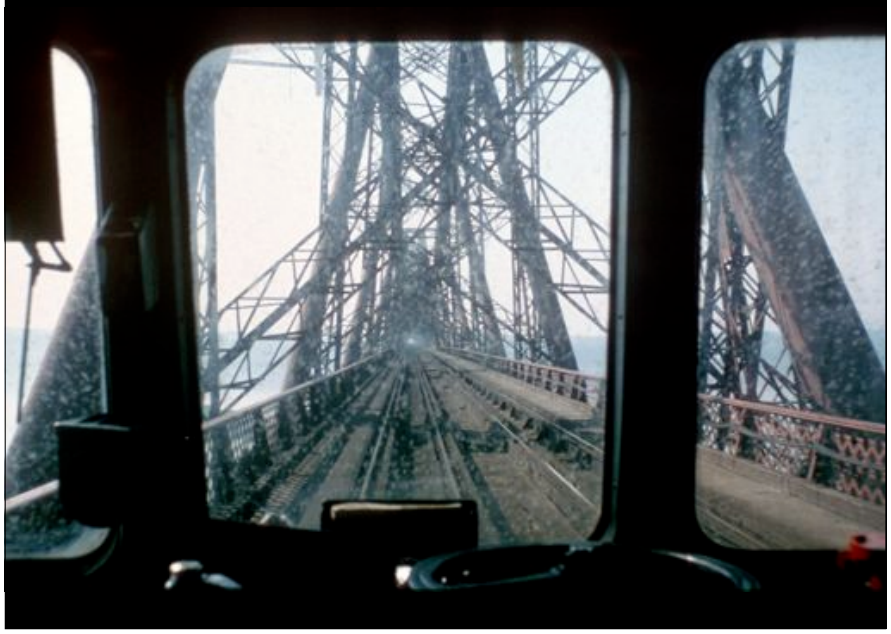

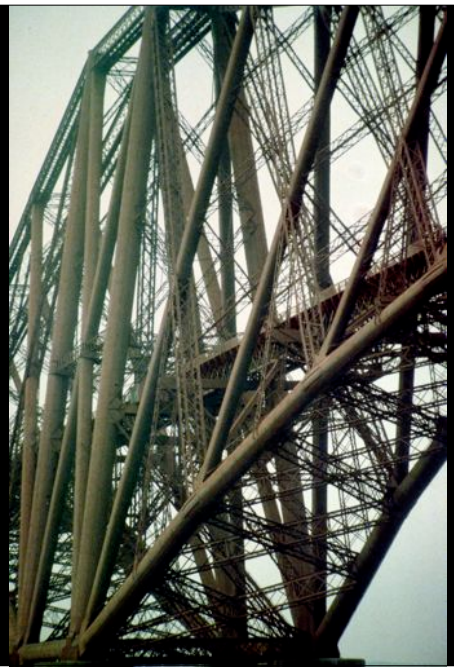

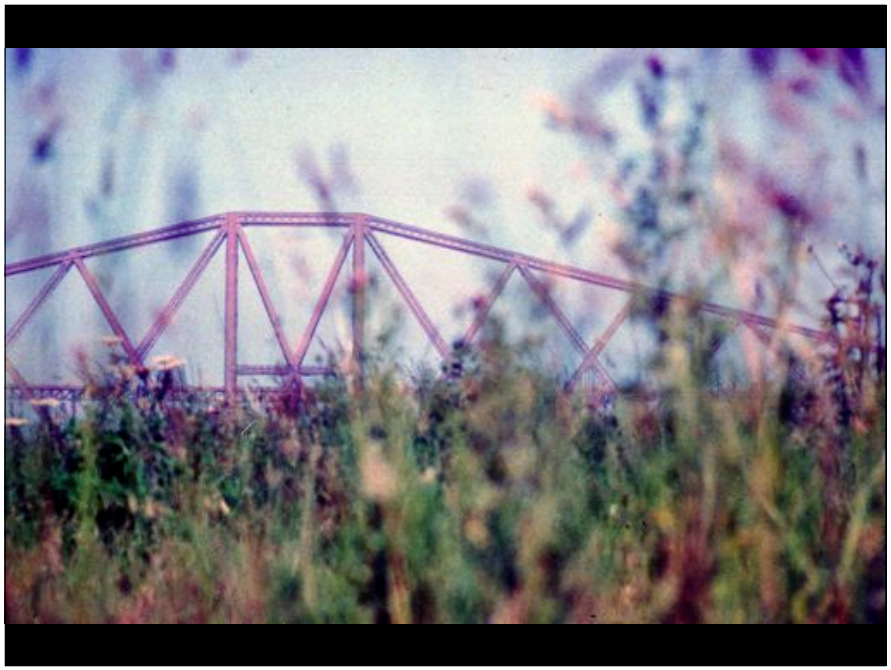

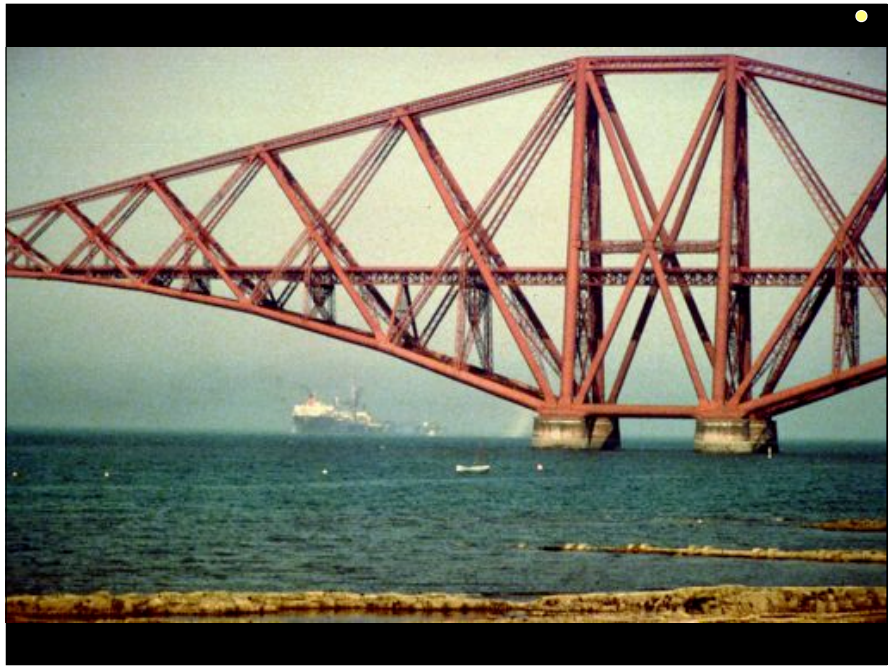

can you identify tension and compression?

Social-Scientific-Symbolic

Eads Br.
Garabit Br.
Forth Br.

Economy-Efficiency-Elegance

Eiffel Tower Structural Study

introduction to statics

Tools and methods for structural analysis

Free body diagrams
Equilibrium
Load path

Free Body Diagrams

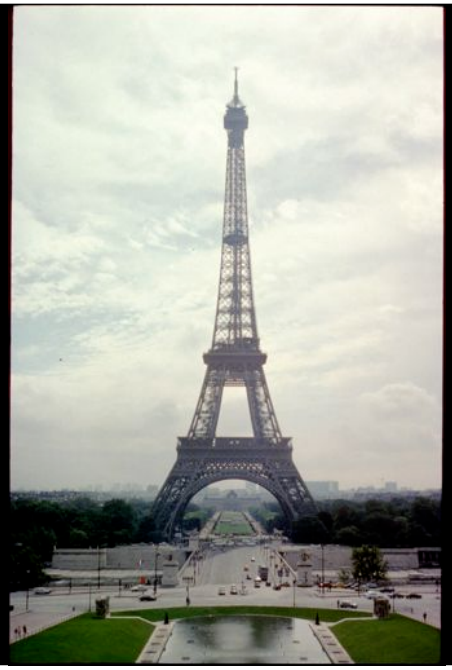

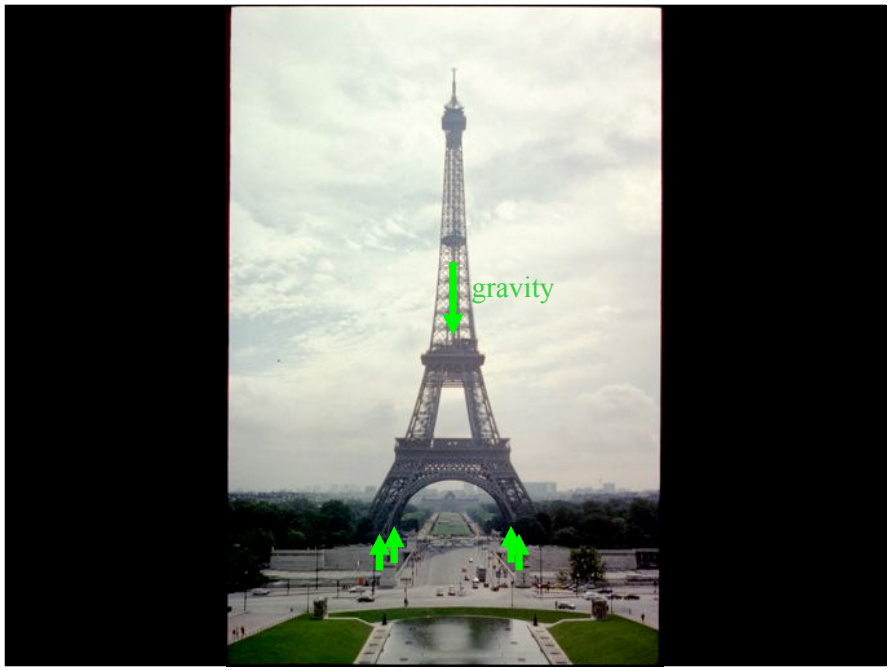
gravity

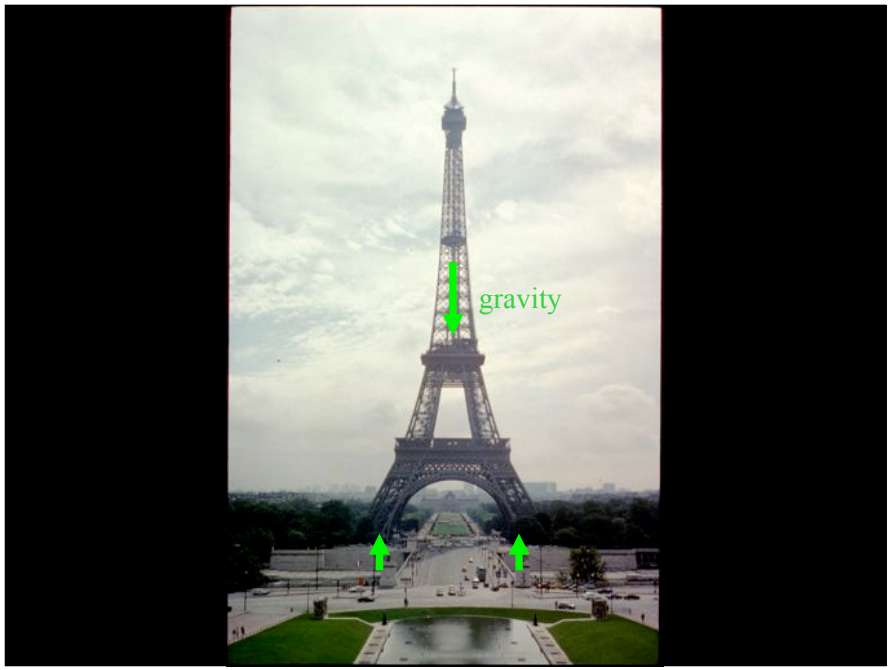
gravity

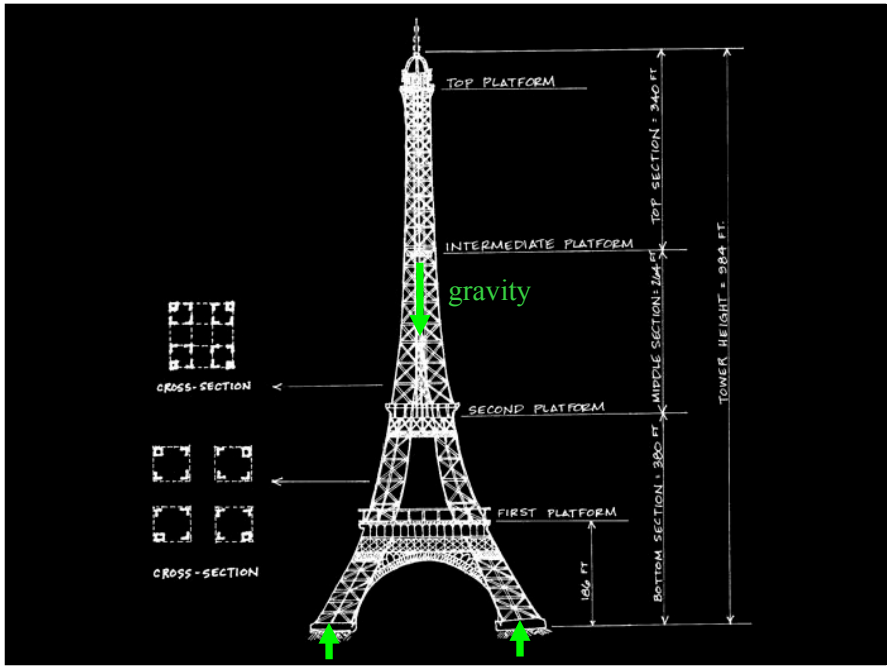
TOP PLATFORM
INTERMEDIATE PLATFORM
gravity
SECOND PLATFORM
FIRST PLATFORM
CROSS-SECTION
CROSS-SECTION
TOP SECTION = 340 FT.
MIDDLE SECTION = 214 FT.
BOTTOM SECTION = 380 FT.
TOWER HEIGHT = 984 FT.
186 FT

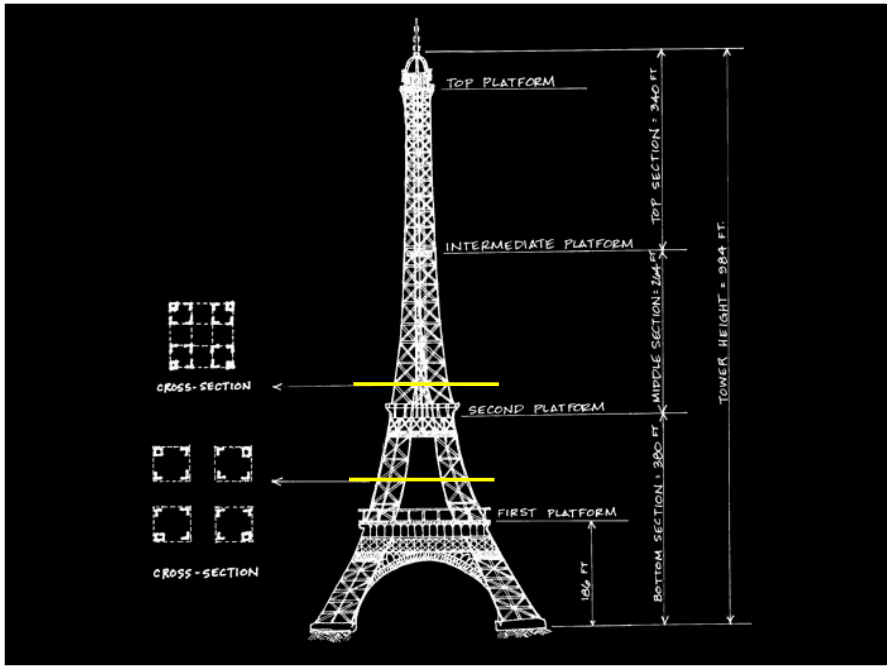
TOP PLATFORM
INTERMEDIATE PLATFORM
SECOND PLATFORM
FIRST PLATFORM
CROSS-SECTION
CROSS-SECTION
TOP SECTION = 340 FT.
MIDDLE SECTION = 214 FT.
BOTTOM SECTION = 380 FT.
TOWER HEIGHT = 984 FT.
186 FT

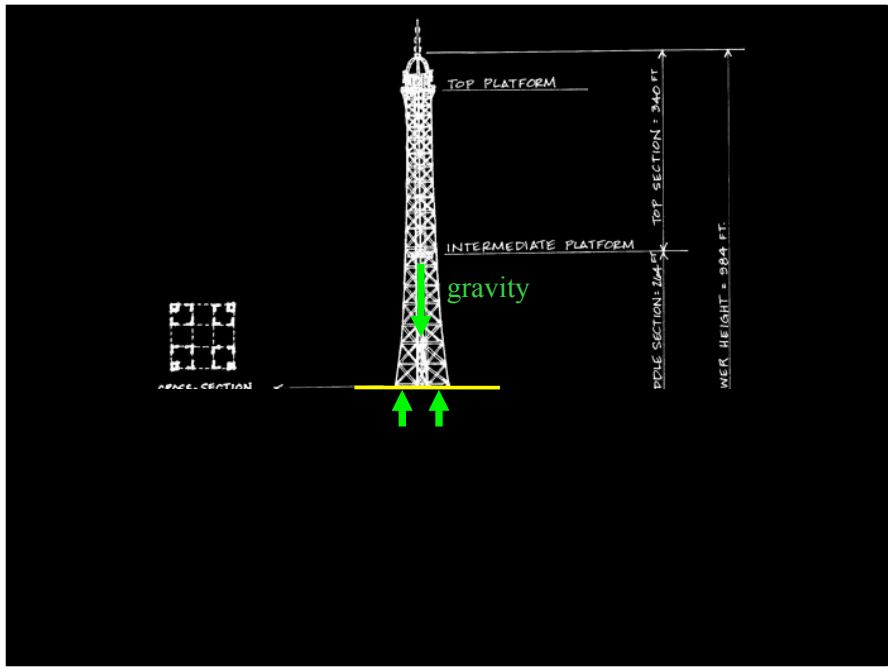
TOP PLATFORM
INTERMEDIATE PLATFORM
gravity

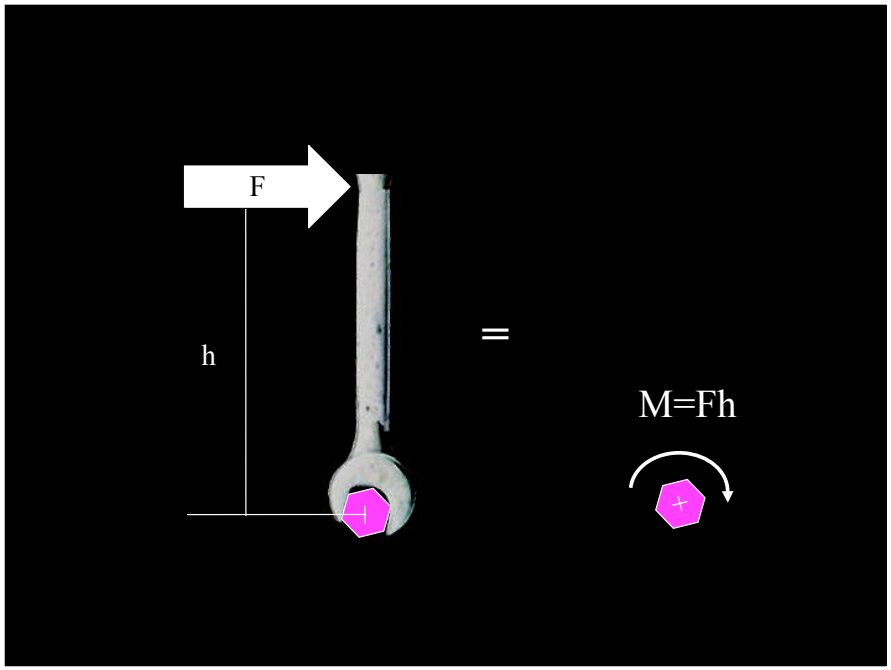
F
h
=
M=Fh

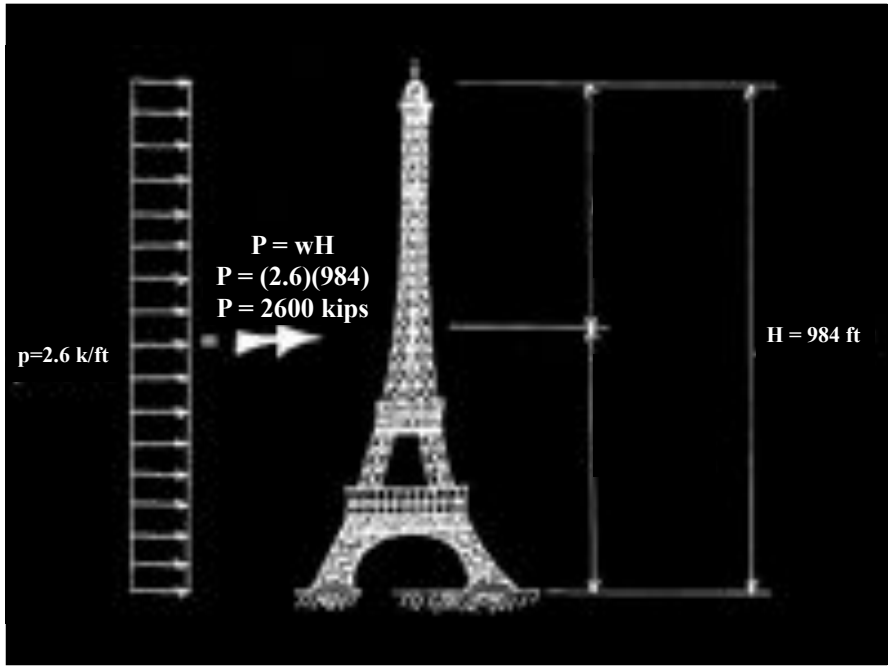
P = wH
P = (2.6)(984)
P = 2600 kips
p=2.6 k/ft
H = 984 ft

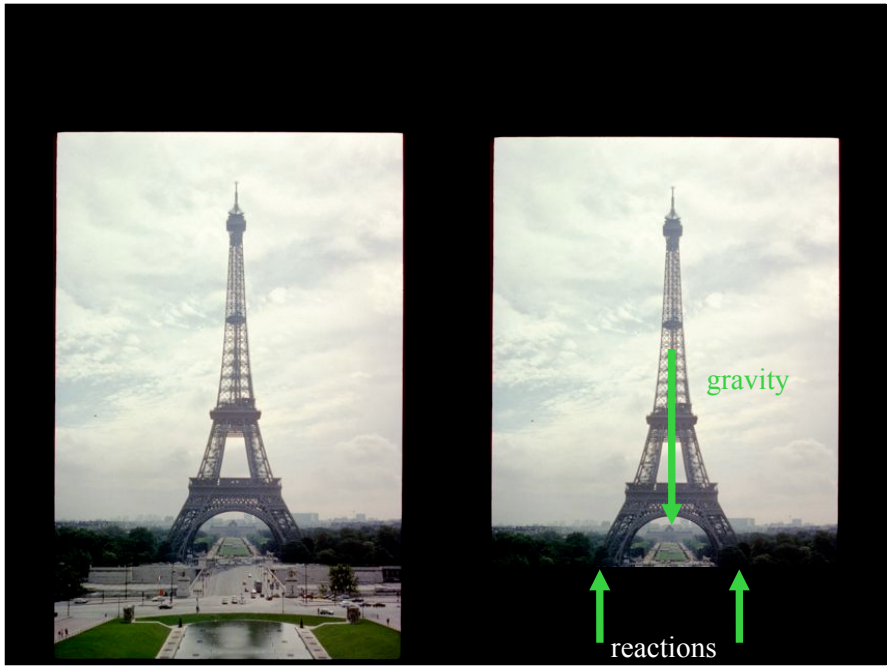
gravity
reactions

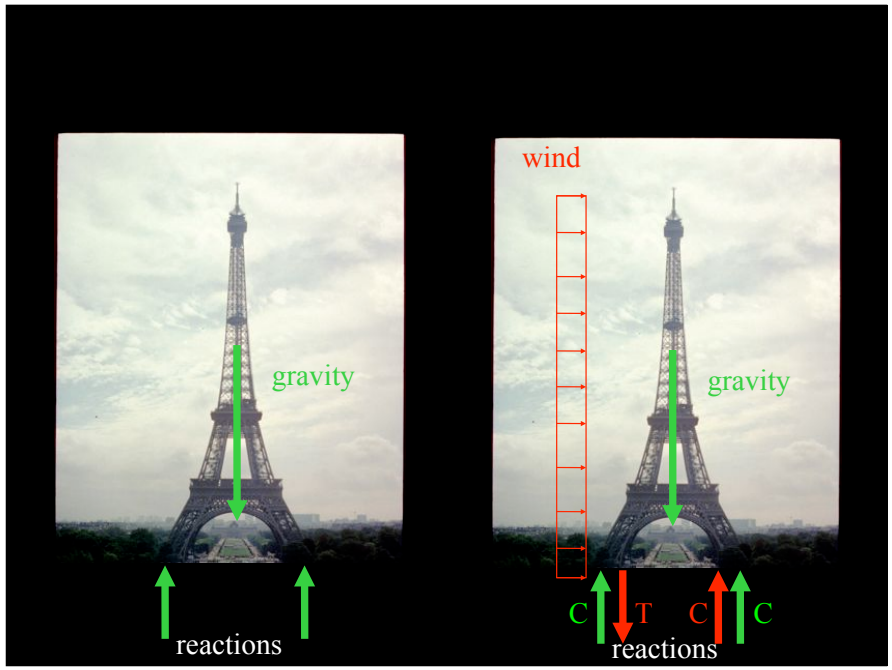
gravity
reactions
wind
gravity
C
T
C
C
reactions

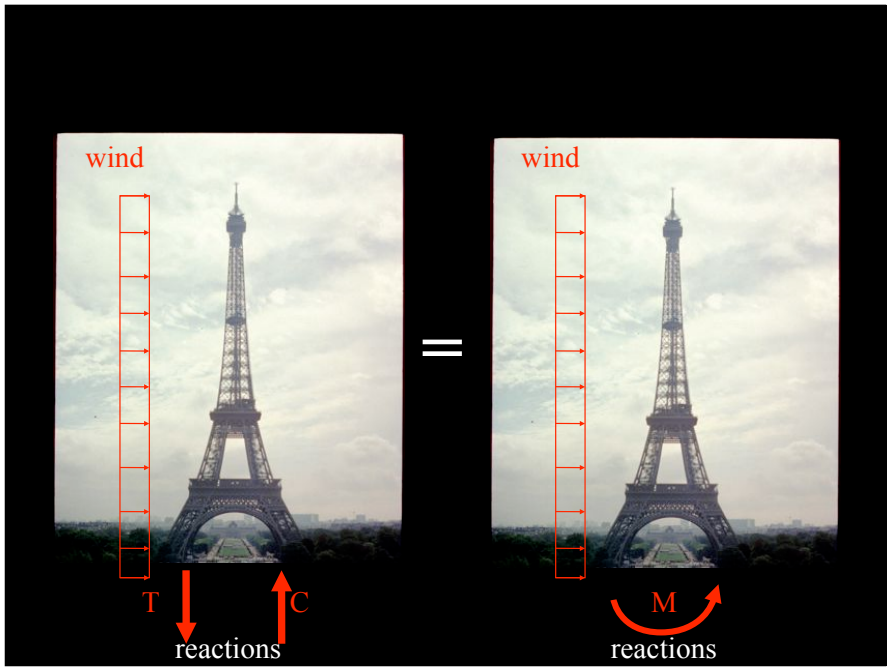
wind
T
C
reactions
=
wind
M
reactions

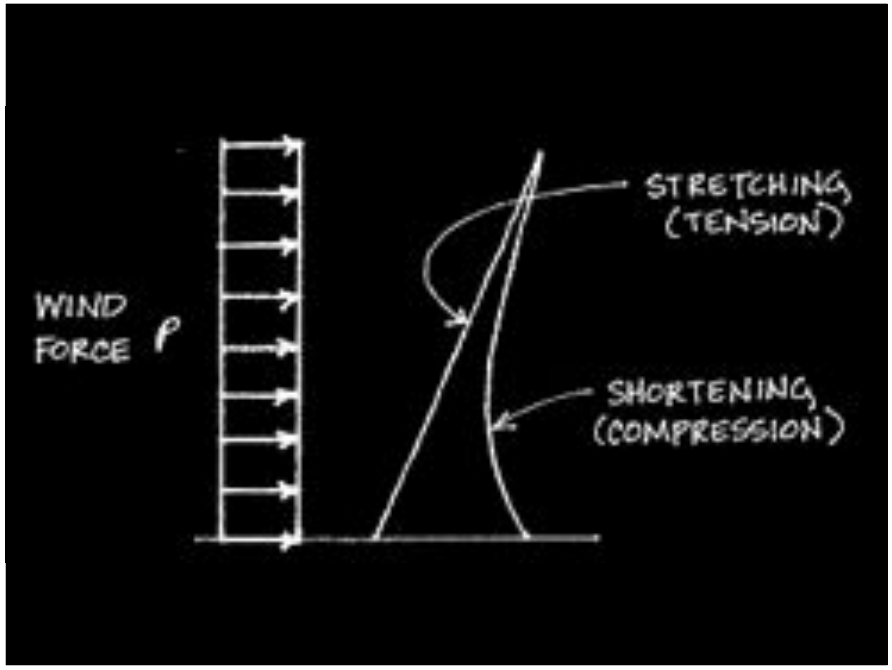
WIND
FORCE P
STRETCHING
(TENSION)
SHORTENING
(COMPRESSION)

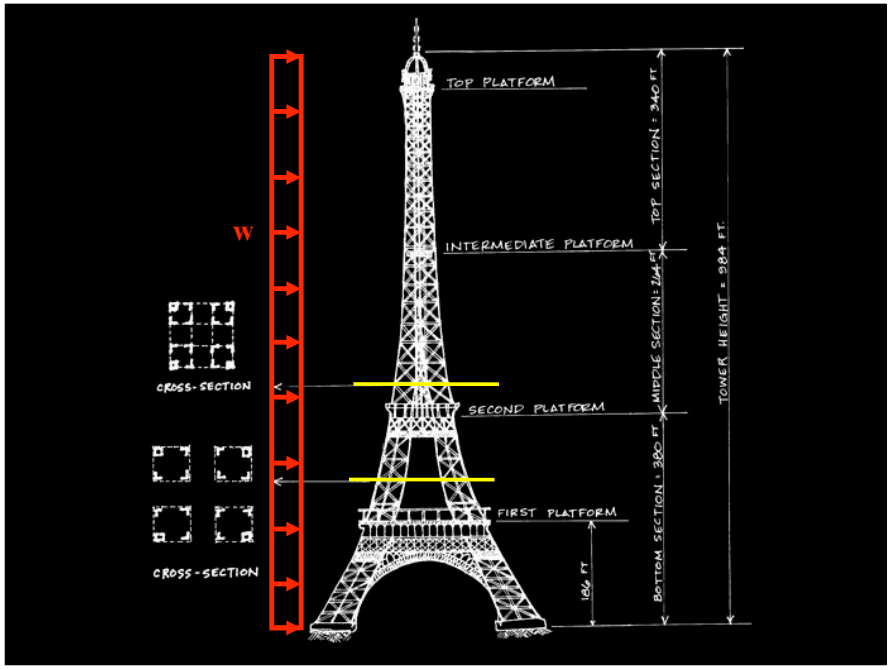

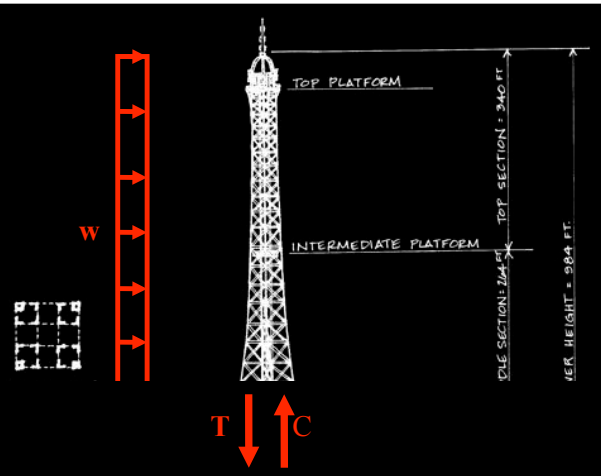

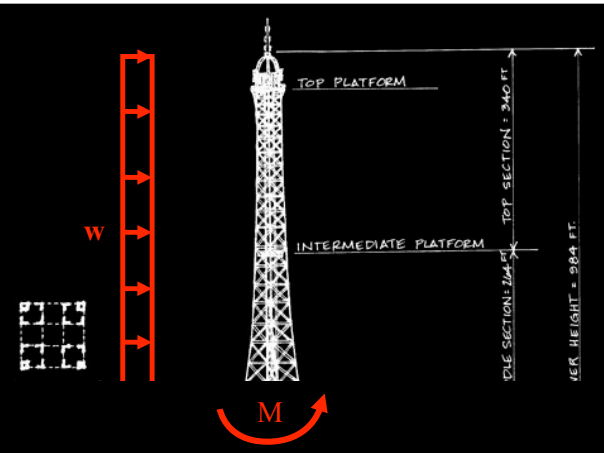

w
CROSS-SECTION
CROSS-SECTION
TOP PLATFORM
INTERMEDIATE PLATFORM
SECOND PLATFORM
FIRST PLATFORM
TOP SECTION = 340 FT
MIDDLE SECTION = 214 FT
BOTTOM SECTION = 380 FT
TOWER HEIGHT = 984 FT.
186 FT

Civil Engineering Units

- Lots of imperial units..
- The kip? kip = kilopound = 1000 lb
- The psf? a pound per square foot
  - say you weigh 150 lb and are standing on a part of the floor which is 1ft x 1ft, you are = 150psf
  - other way – say a constant wind of 40 psf is blowing on a building which is 100ft x 100ft across – the force is 40psf X 100ft X 100ft = 40,000 lb
  - 40,000 lb = 40 kips
- Also… psi and ksi, pound/sq. in, and kip/sq. in
  - Materials may be described as having limit stresses in psi or ksi, e.g., typical yield stress of steel = 50 ksi

Equilibrium

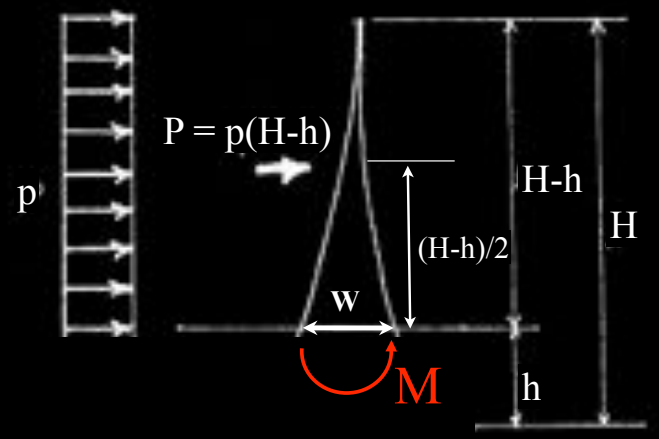

$\Sigma M_{section} = 0 \rightarrow M - p(H-h)(H-h)/2 = 0$

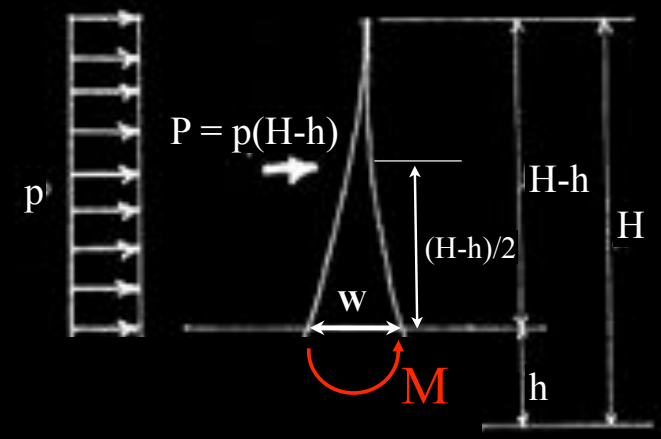

$\Sigma M_{section} = 0 \rightarrow M - p(H-h)(H-h)/2 = 0$

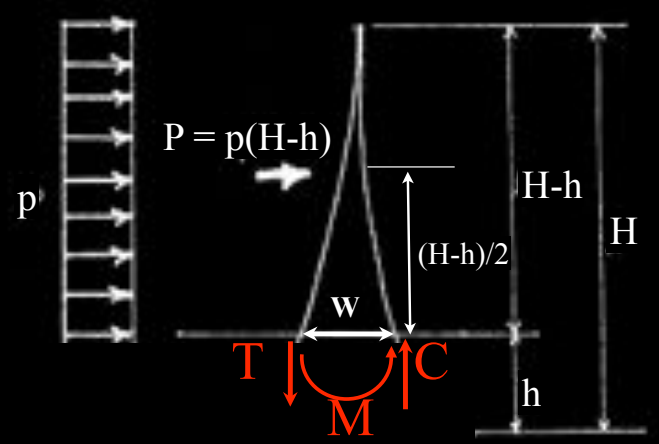

$M=[p(H-h)][(H-h)/2]=P(H-h)/2$

$M=[p(H-h)][(H-h)/2]=P(H-h)/2$

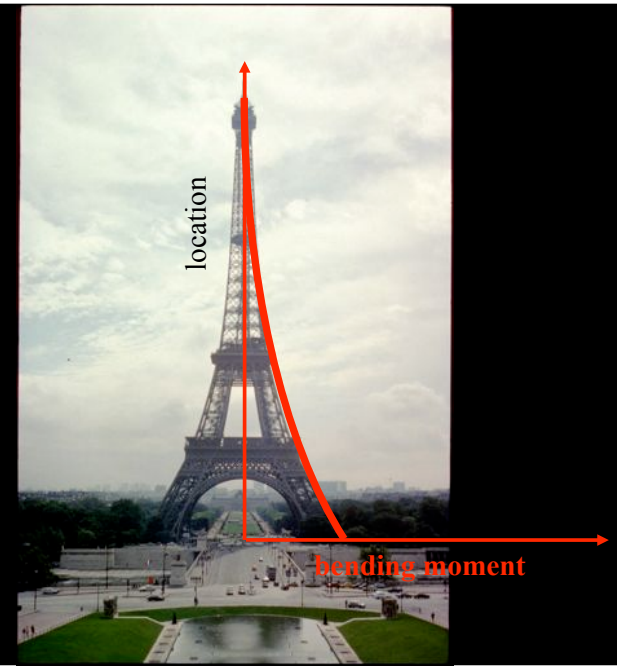

$C = -T = M/w$

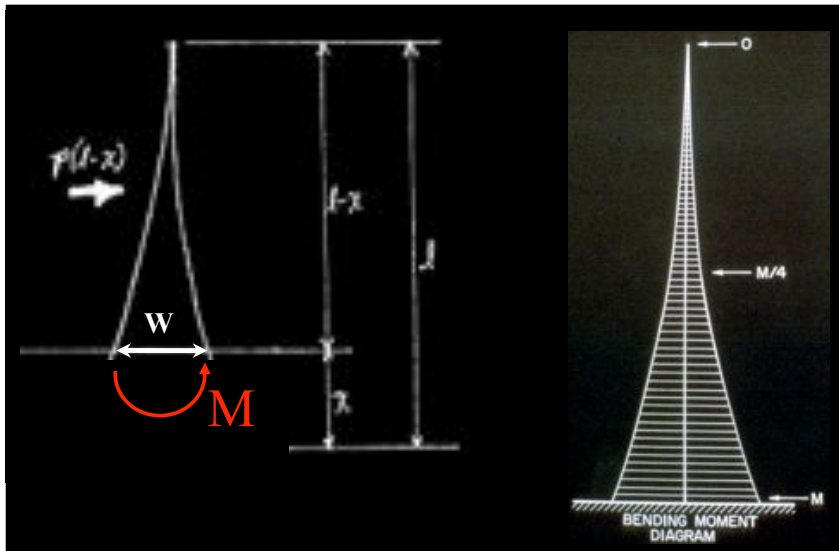

$M=[p(H-h)][(H-h)/2]=p(H-h)^2/2$

Load path

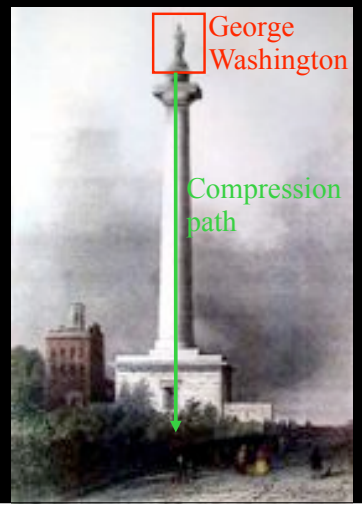

or, how the load travels to the ground

All forces or loads must eventually get to the ground.
Can we trace the path of tension of compression?

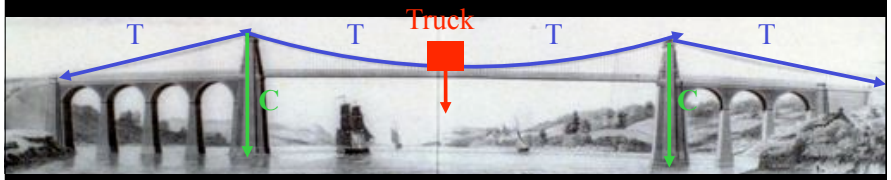

All forces or loads must eventually get to the ground.
Can we trace the path of tension of compression?

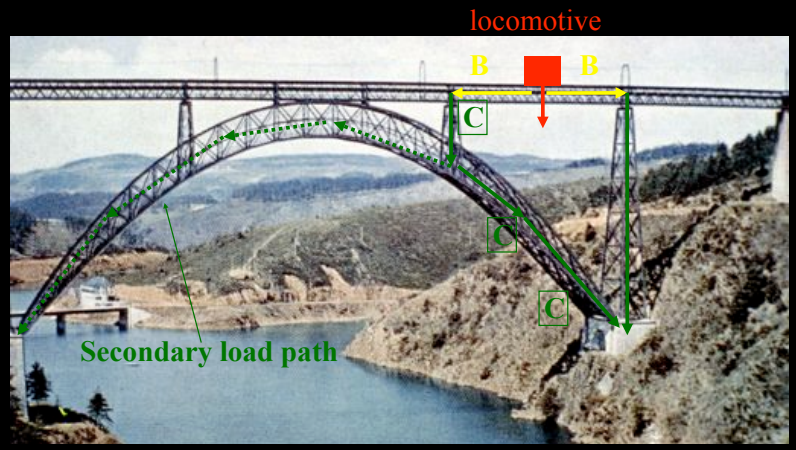

All forces or loads must eventually get to the ground.
Can we trace the path of tension of compression?

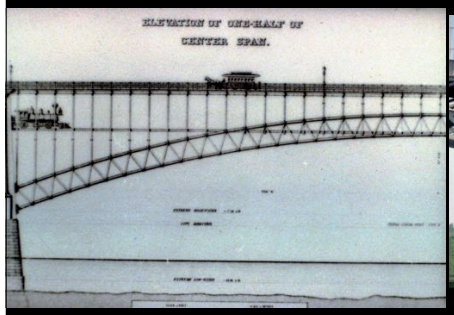

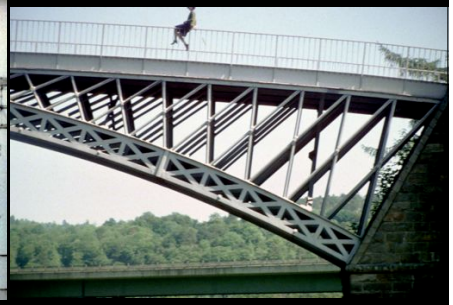

Pick the person on the railing, the carriage, or the locomotive - describe the load path for the force you have selected...